Copyright 2011 Simon LE MAREC – L'Echiquier Domloupéen

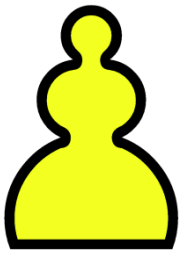

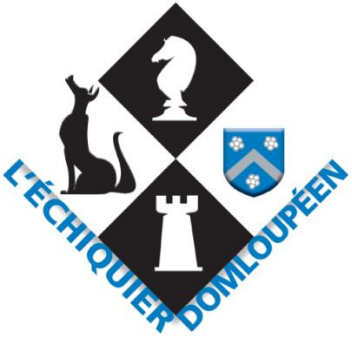

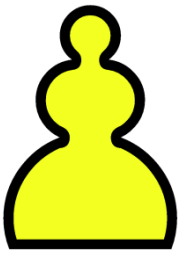

Parcours du pion (45 min.)

Samedi 4 juin 2011

exemple

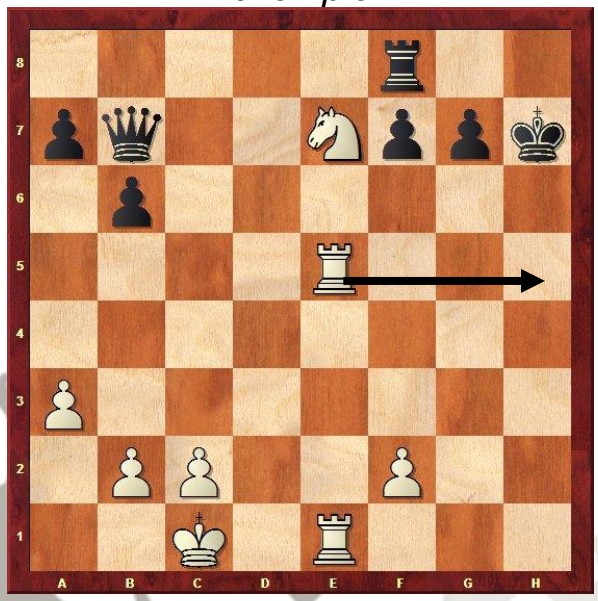

1.

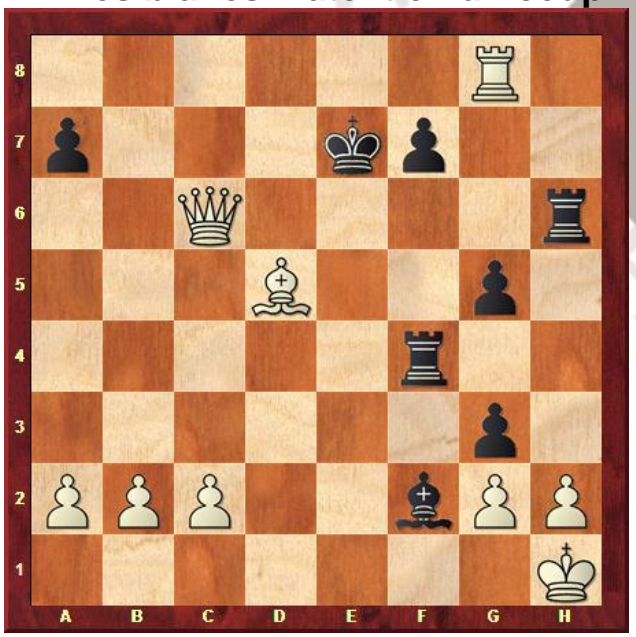

Les blancs matent en un coup

2.

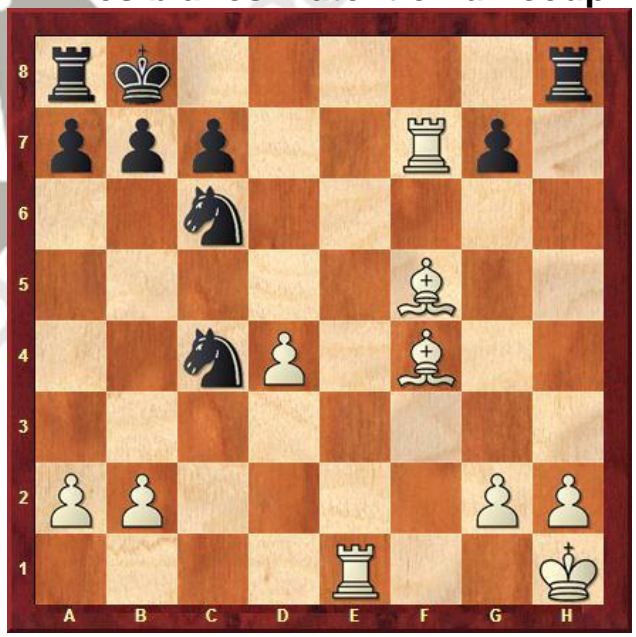

Les blancs matent en un coup

Copyright 2011 Simon LE MAREC – L'Echiquier Domloupéen

3.

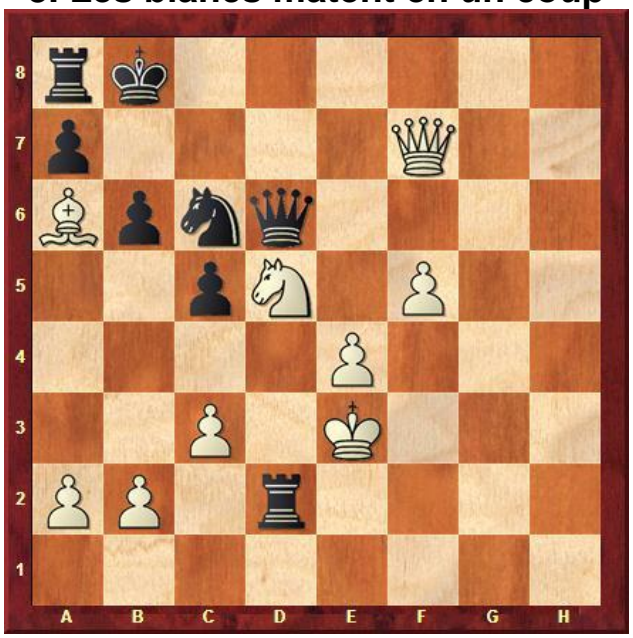

Les blancs matent en un coup

4.

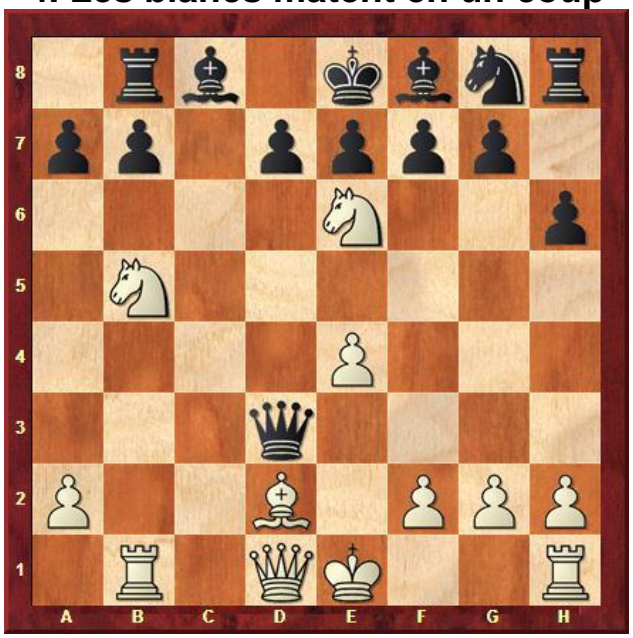

Les blancs matent en un coup

5.

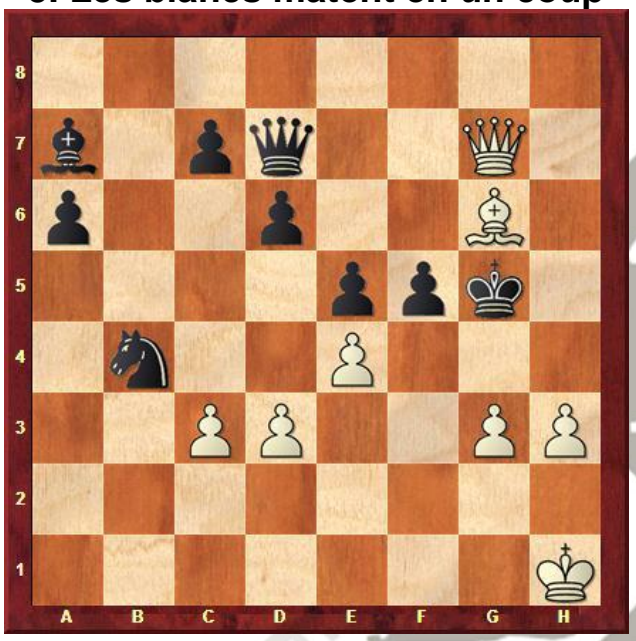

Les blancs matent en un coup

6.

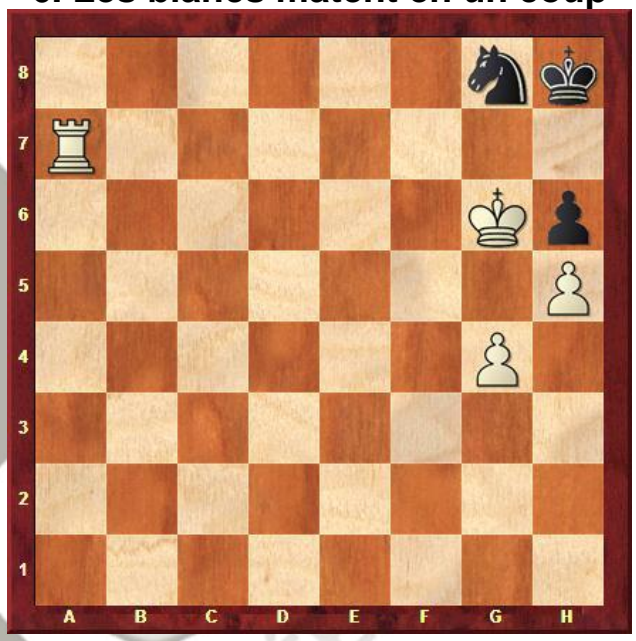

Les blancs matent en un coup

7.

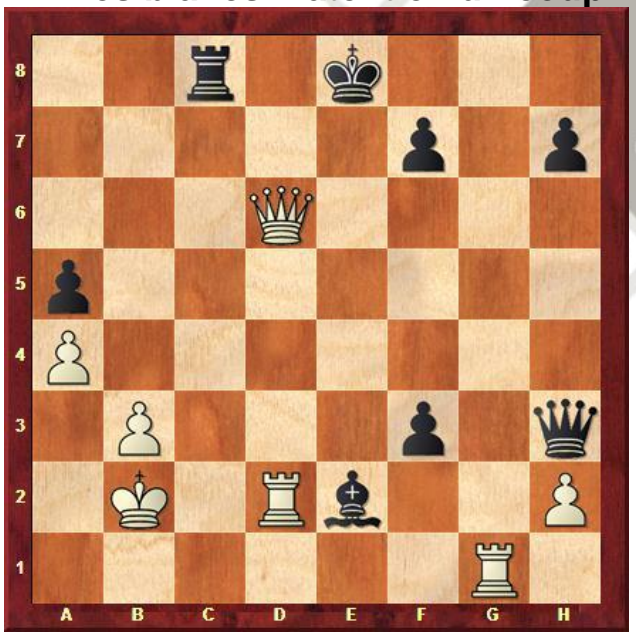

Les blancs matent en un coup

8.

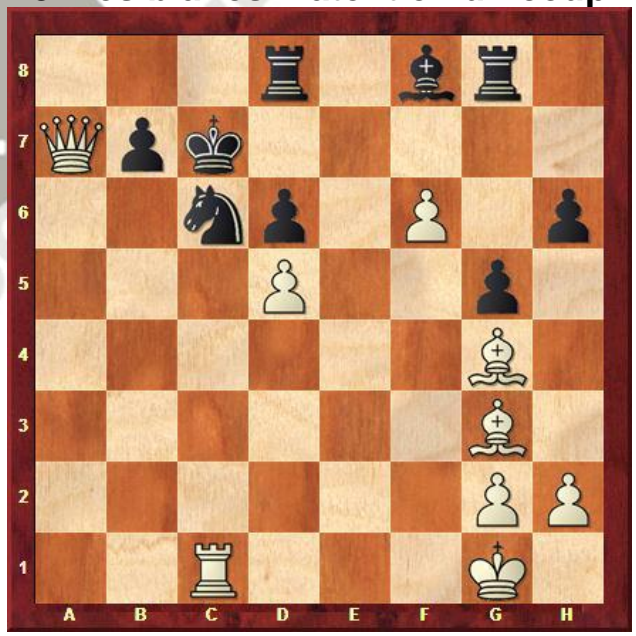

Les blancs matent en un coup

Copyright 2011 Simon LE MAREC – L'Echiquier Domloupéen

9.

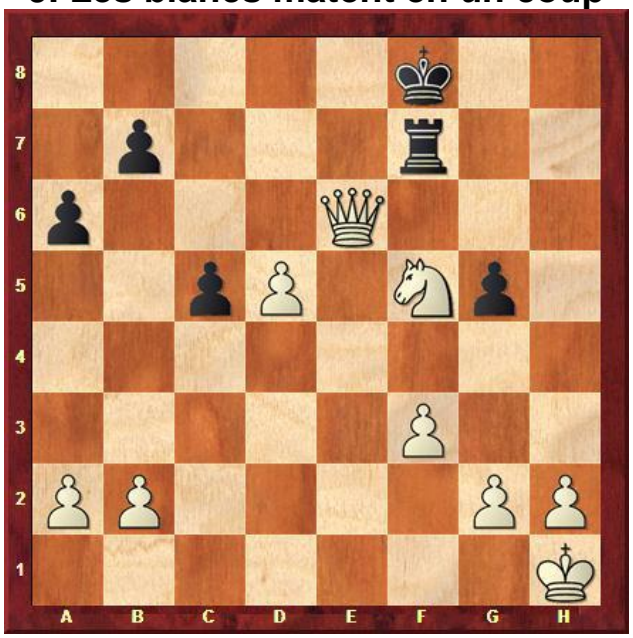

Les blancs matent en un coup

10.

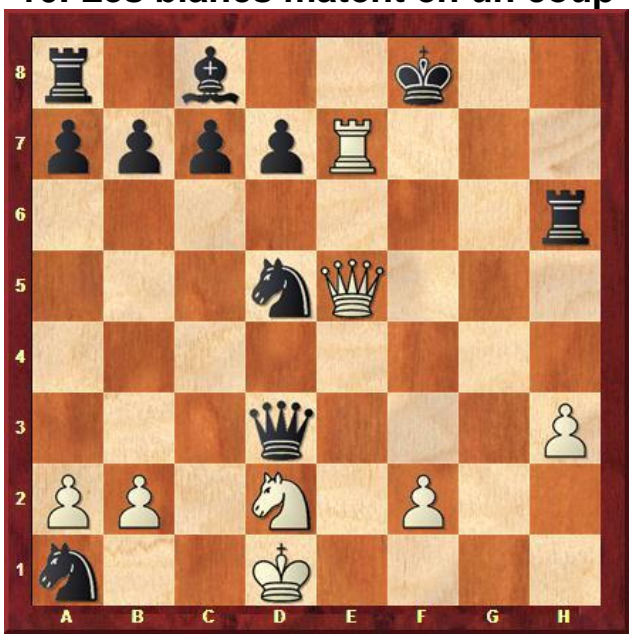

Les blancs matent en un coup

11.

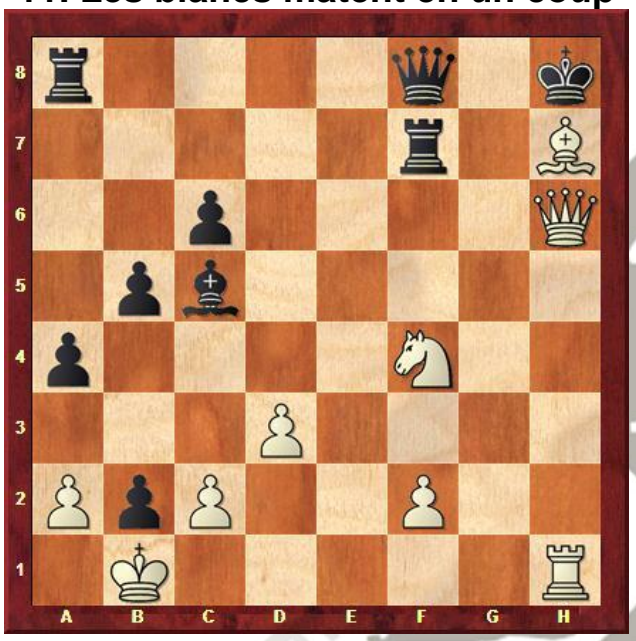

Les blancs matent en un coup

12.

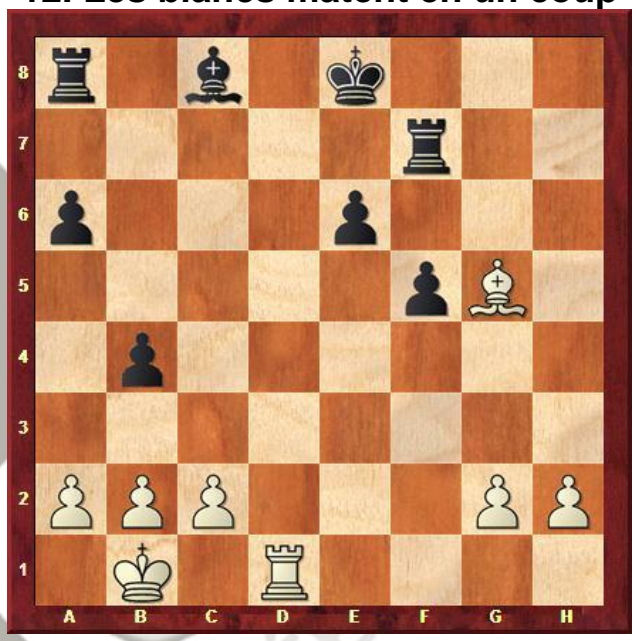

Les blancs matent en un coup

13.

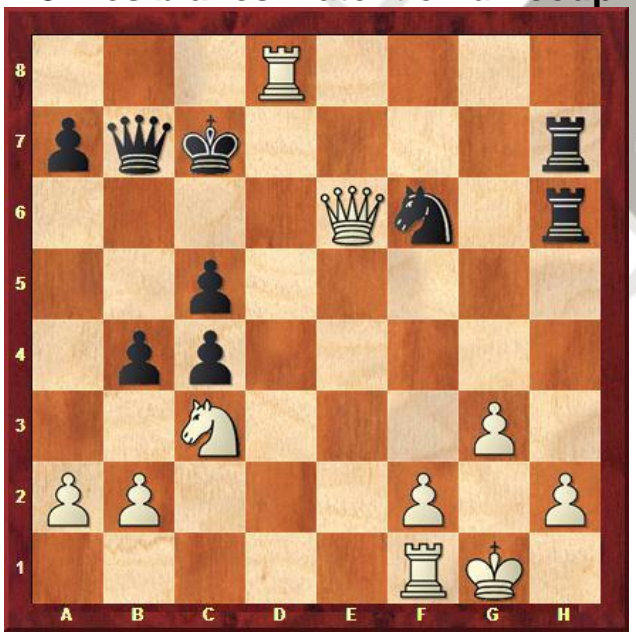

Les blancs matent en un coup

14.

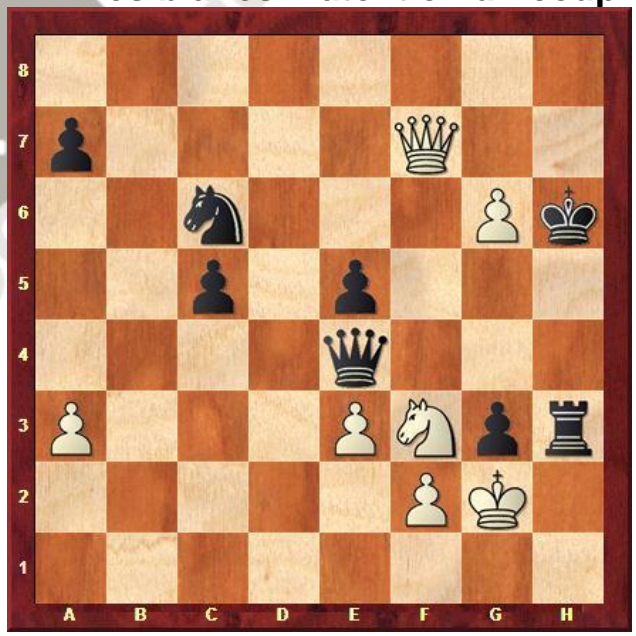

Les blancs matent en un coup

Copyright 2011 Simon LE MAREC – L'Echiquier Domloupéen

15.

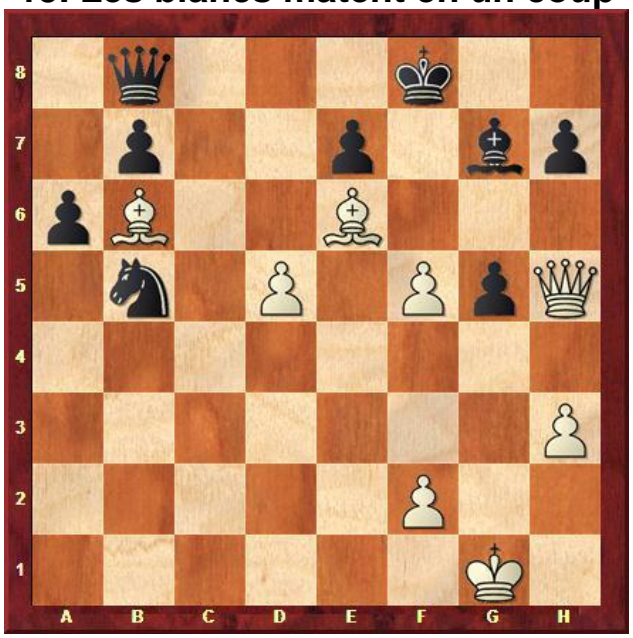

Les blancs matent en un coup

16.

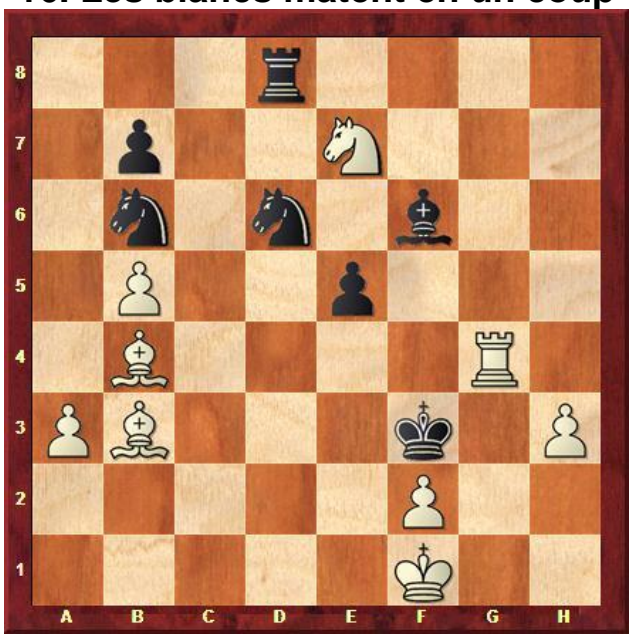

Les blancs matent en un coup

17.

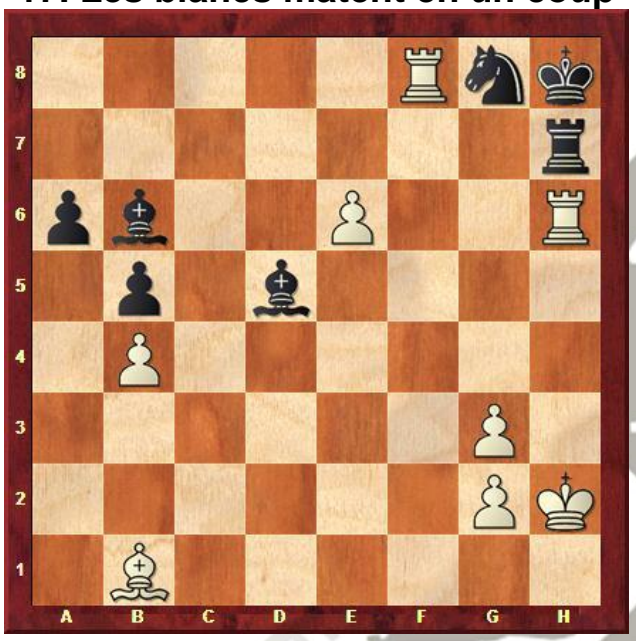

Les blancs matent en un coup

18.

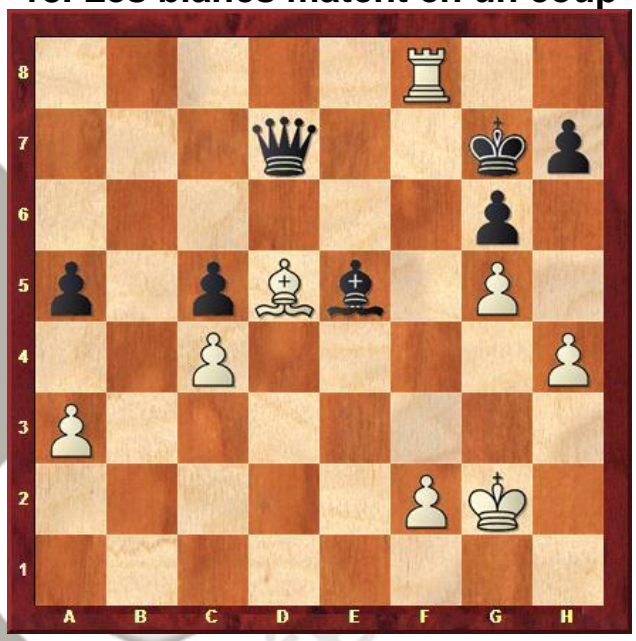

Les blancs matent en un coup

19.

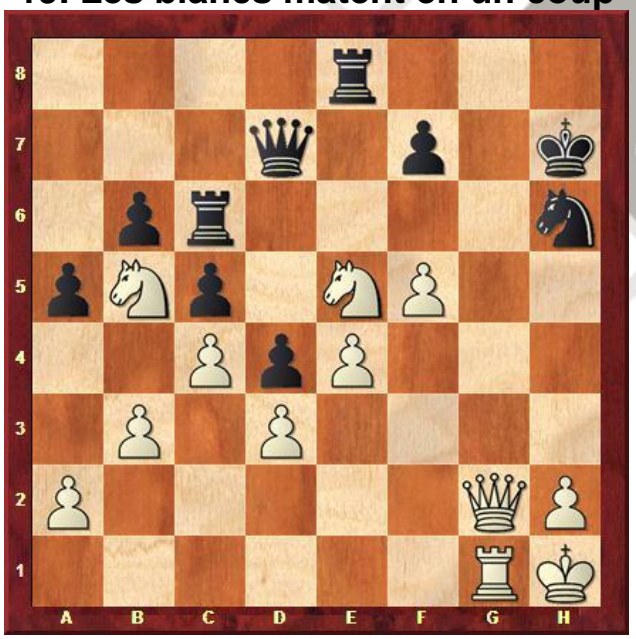

Les blancs matent en un coup

20. Les blancs matent en un coup

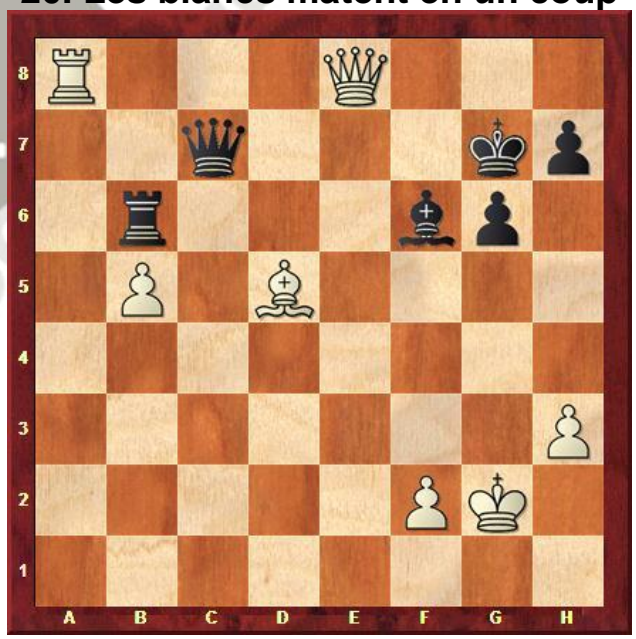

Copyright 2011 Simon LE MAREC – L'Echiquier Domloupéen

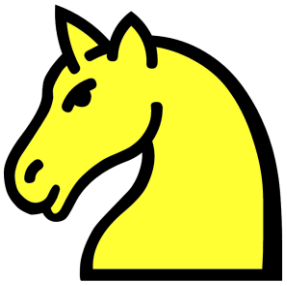

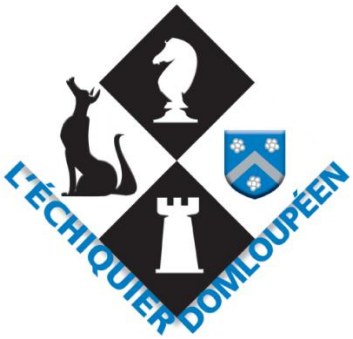

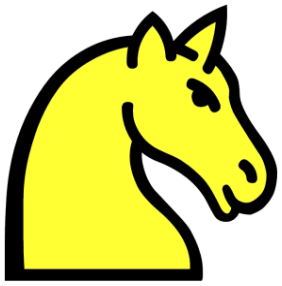

Parcours du cavalier (45 min.)

Samedi 4 juin 2011

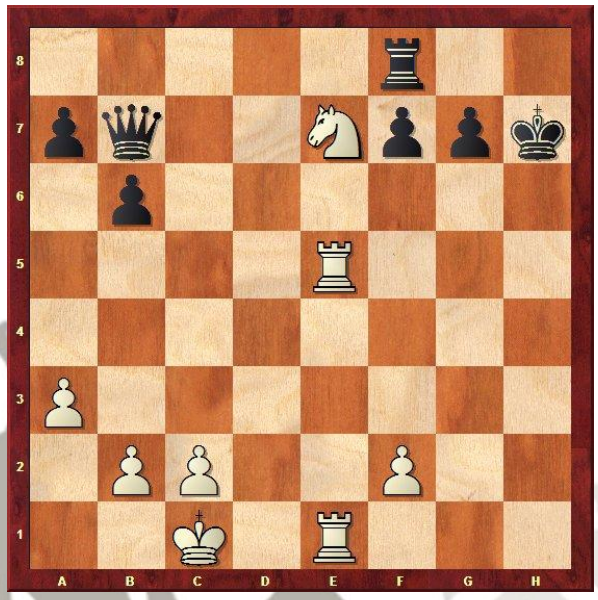

exemple :
Trait aux blancs !

(il faut donner le meilleur coup à jouer et les variantes)

1.

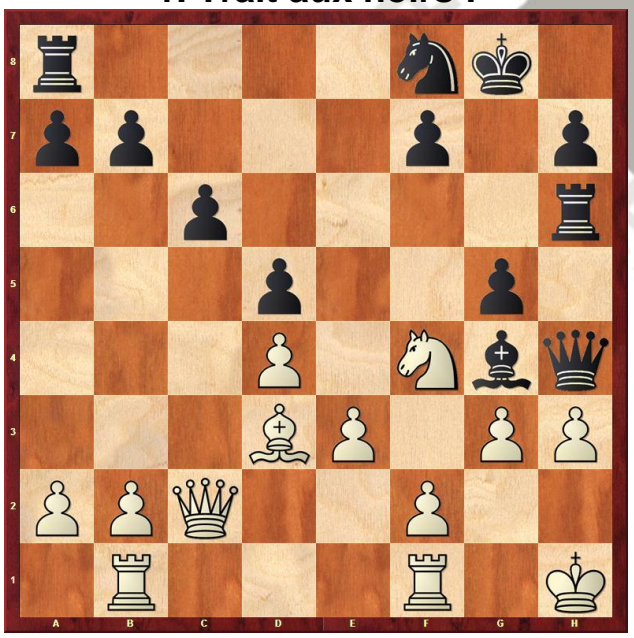

Trait aux noirs !

2.

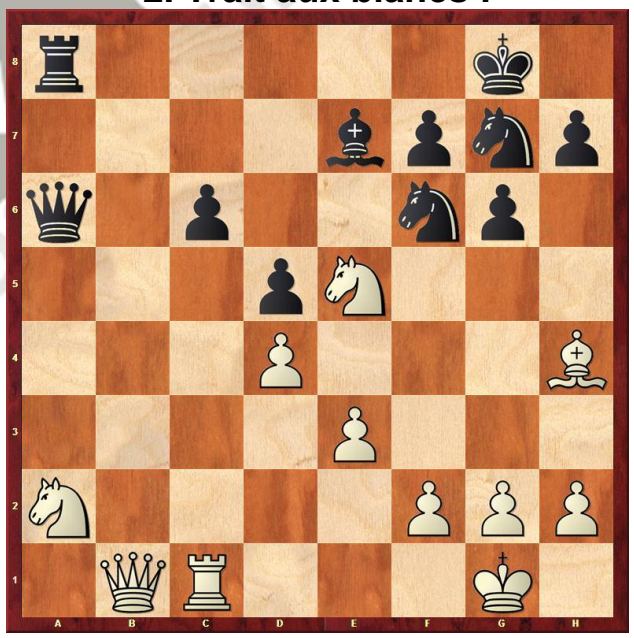

Trait aux blancs !

Copyright 2011 Simon LE MAREC – L'Echiquier Domloupéen

Copyright 2011 Simon LE MAREC – L'Echiquier Domloupéen

3.

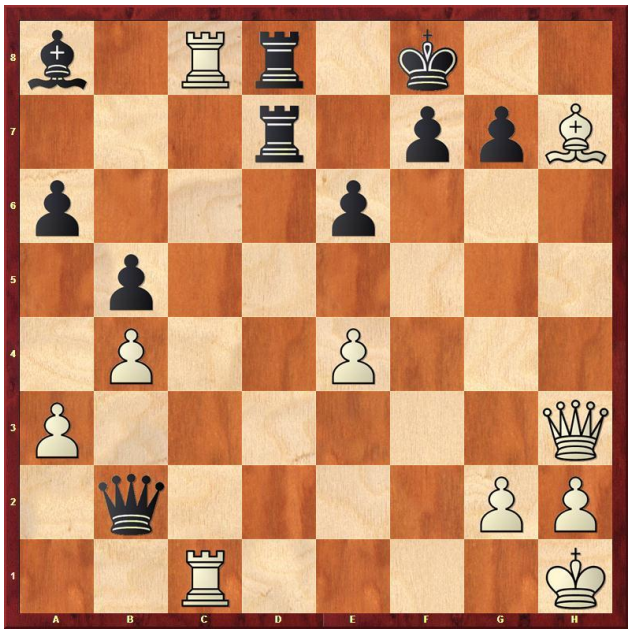

Trait aux noirs !

4.

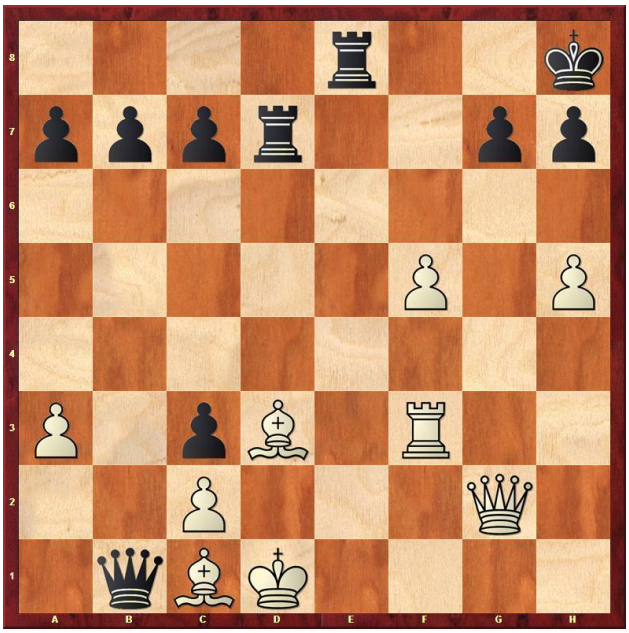

Trait aux noirs !

5.

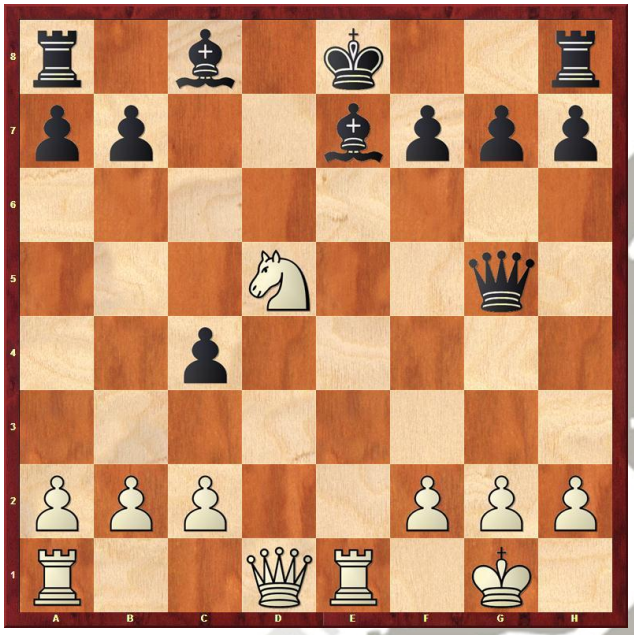

Trait aux blancs !

6.

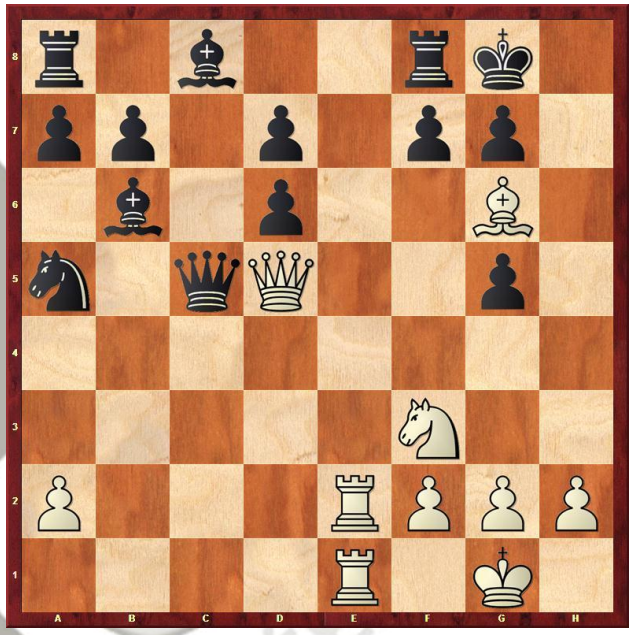

Trait aux blancs !

7.

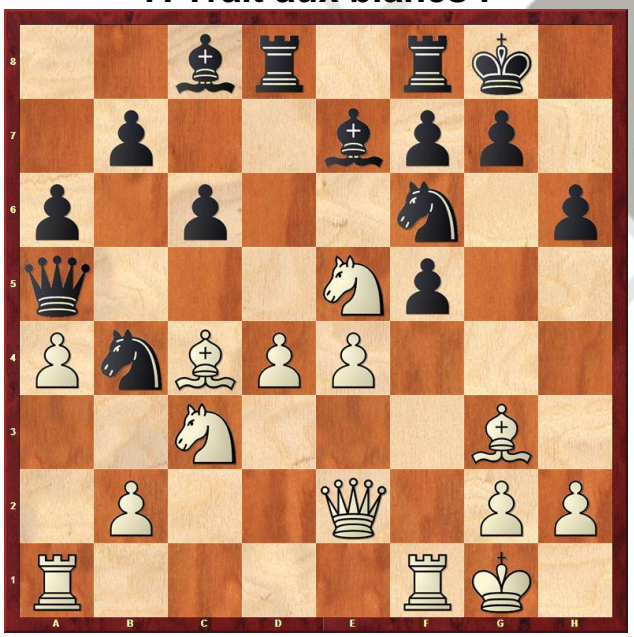

Trait aux blancs !

8.

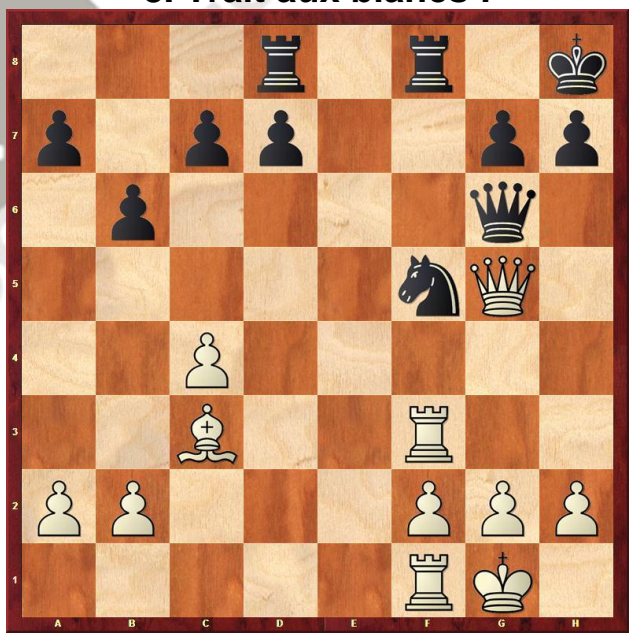

Trait aux blancs !

Copyright 2011 Simon LE MAREC – L'Echiquier Domloupéen

Copyright 2011 Simon LE MAREC – L'Echiquier Domloupéen

9.

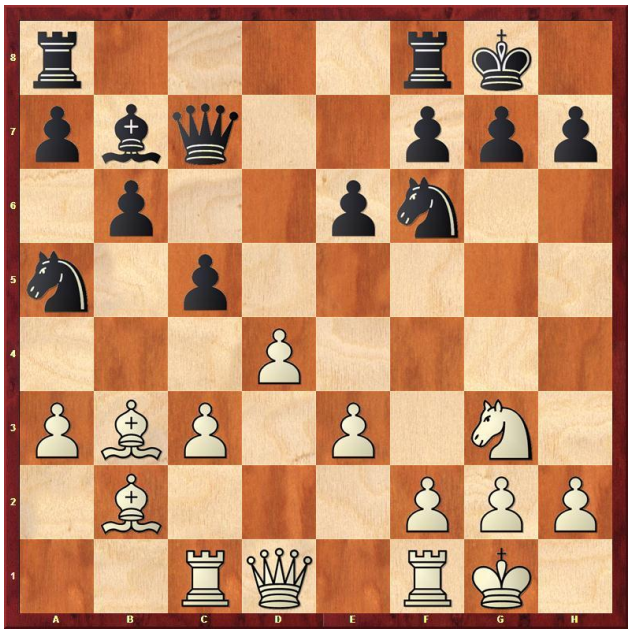

Trait aux noirs !

10.

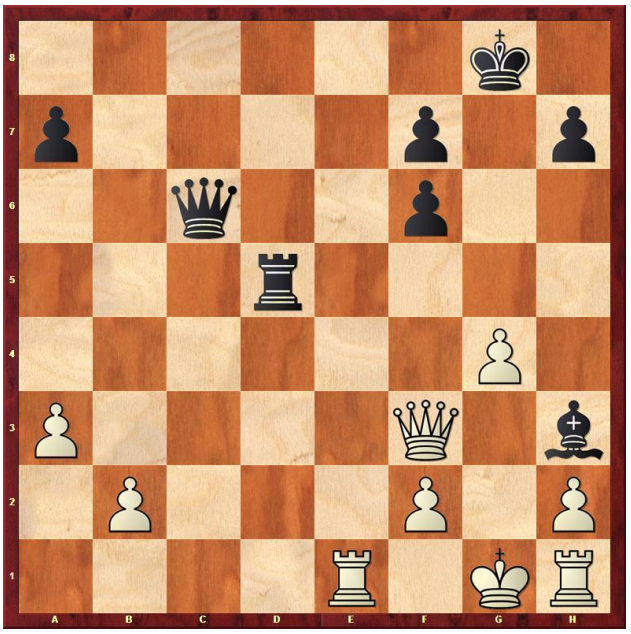

Trait aux noirs !

11. Trait aux blancs !

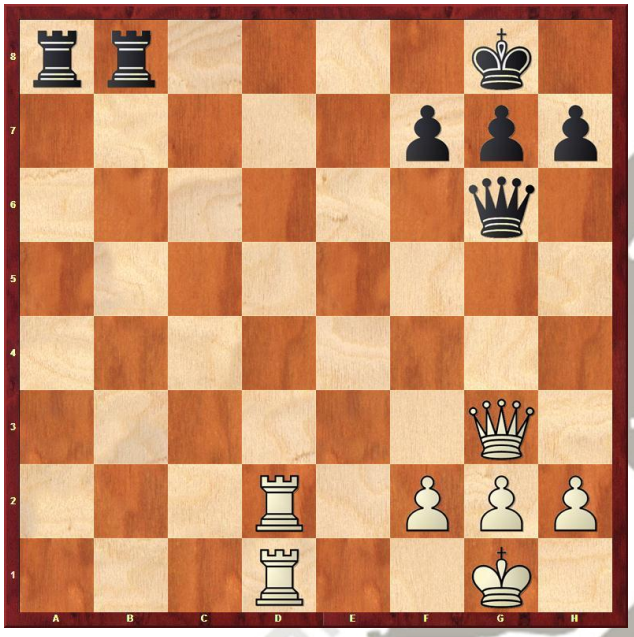

12 Trait aux blancs !

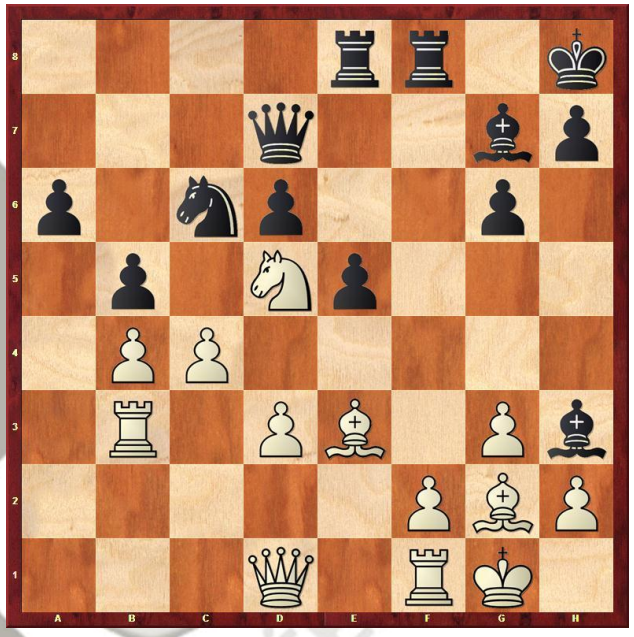

13.

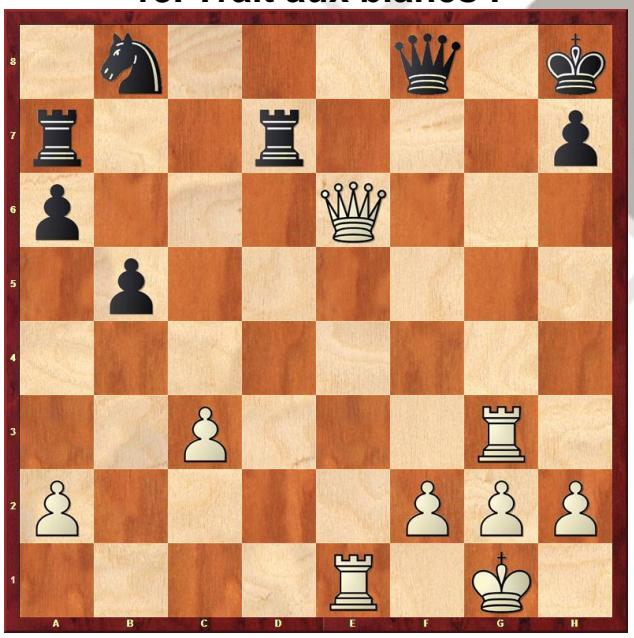

Trait aux blancs !

14. Trait aux blancs !

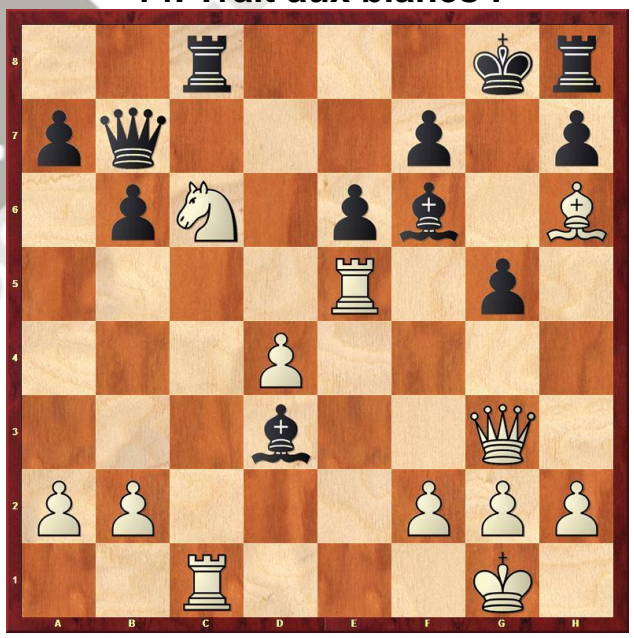

Copyright 2011 Simon LE MAREC – L'Echiquier Domloupéen

Copyright 2011 Simon LE MAREC – L'Echiquier Domloupéen

15. Trait aux blancs !

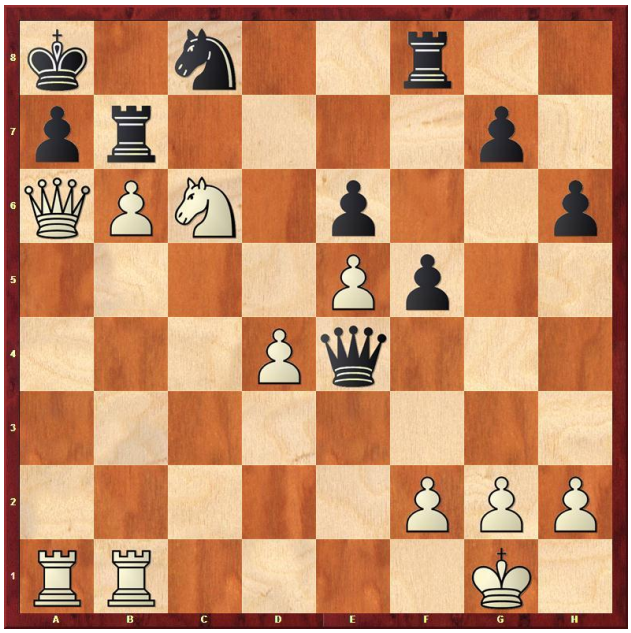

16. Trait aux noirs !

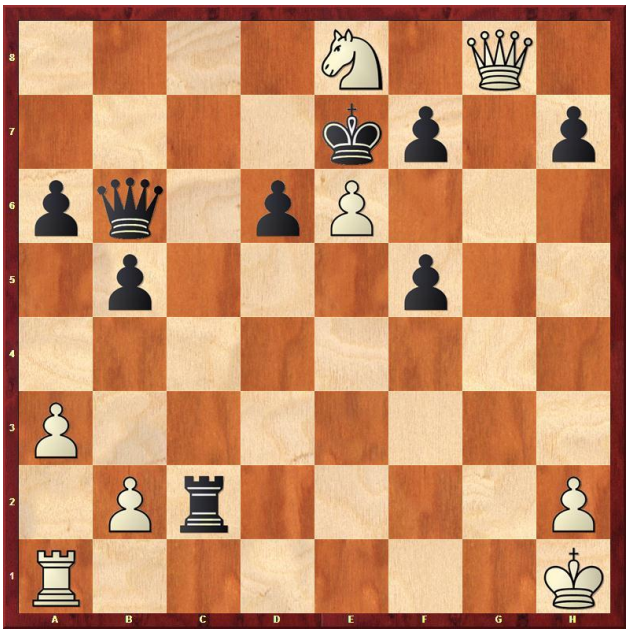

17. Trait aux noirs !

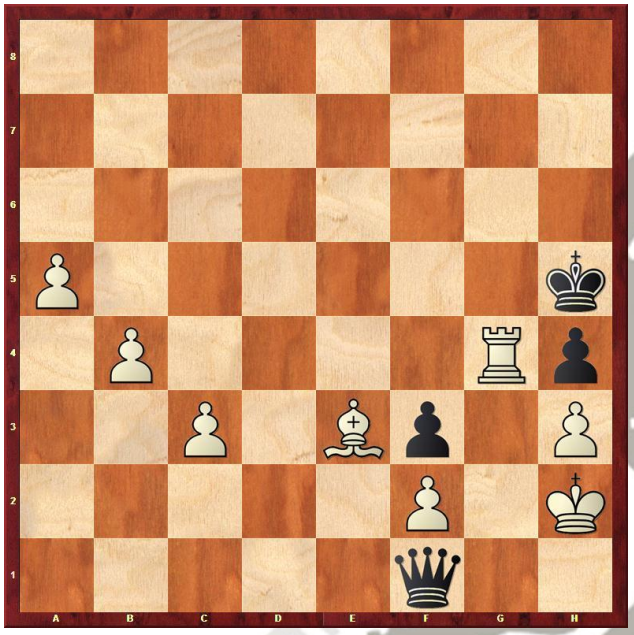

18. Trait aux noirs !

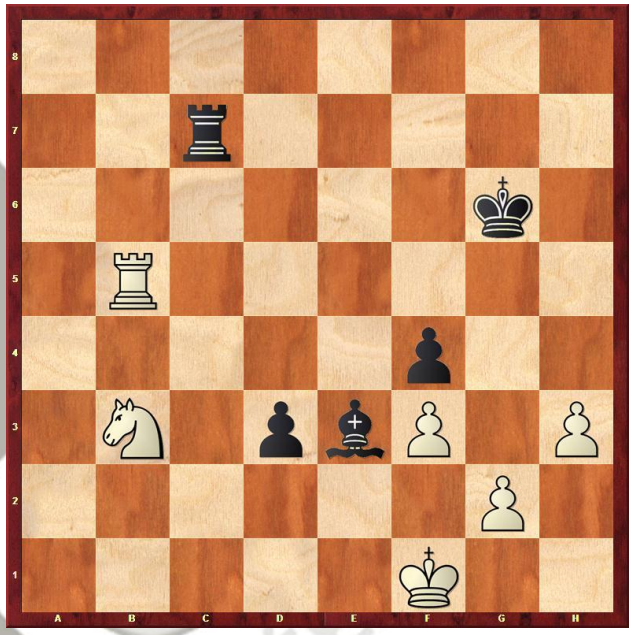

19. Trait aux blancs !

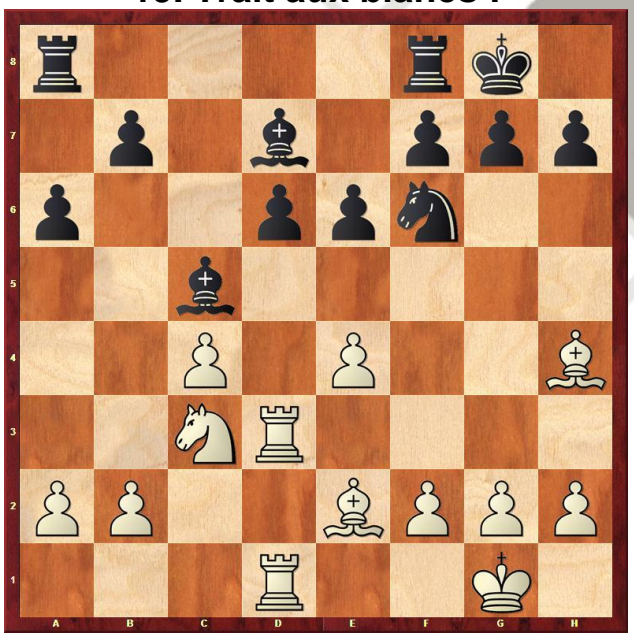

20. Trait aux blancs !

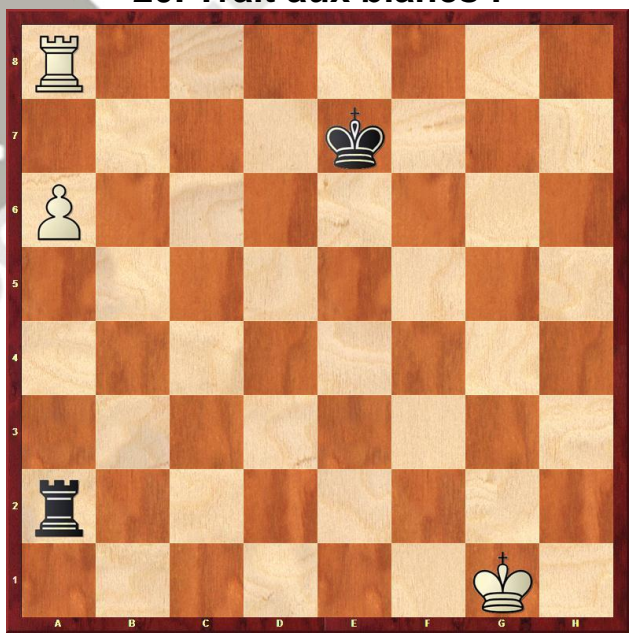

Copyright 2011 Simon LE MAREC – L'Echiquier Domloupéen

Copyright 2011 Simon LE MAREC – L'Echiquier Domloupéen

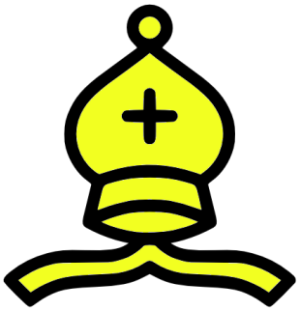

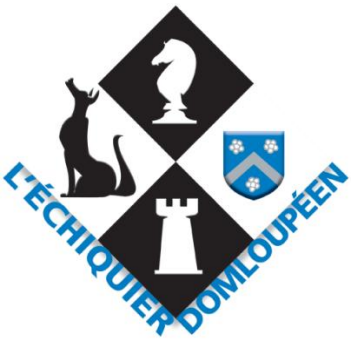

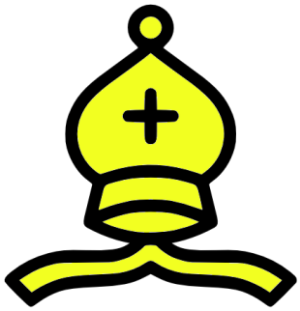

Parcours du fou (1h)

Samedi 4 juin 2011

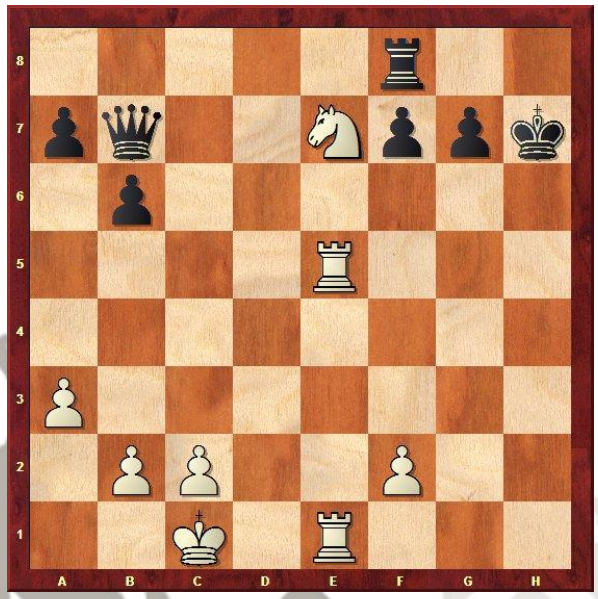

exemple :
Trait aux blancs !

(il faut donner le meilleur coup à jouer et les variantes)

1.

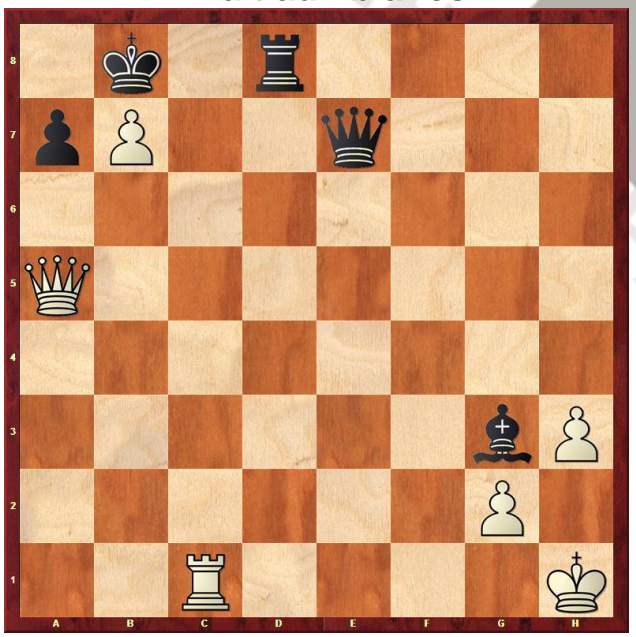

Trait aux blancs !

2.

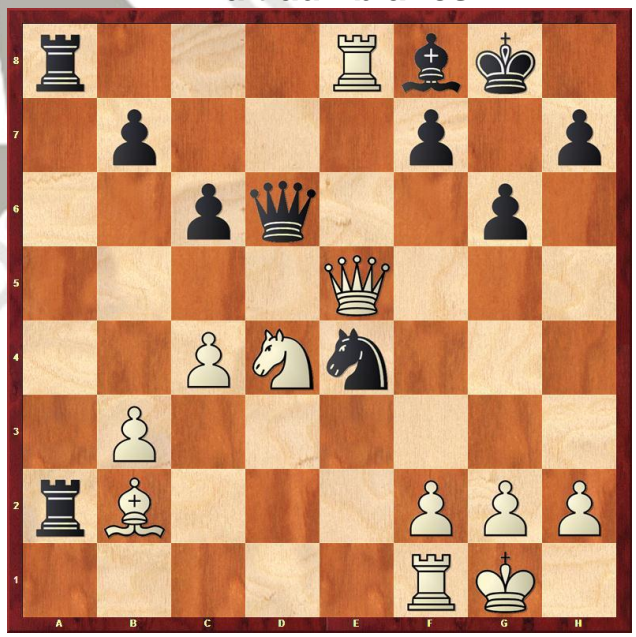

Trait aux blancs !

Copyright 2011 Simon LE MAREC – L'Echiquier Domloupéen

Copyright 2011 Simon LE MAREC – L'Echiquier Domloupéen

3.

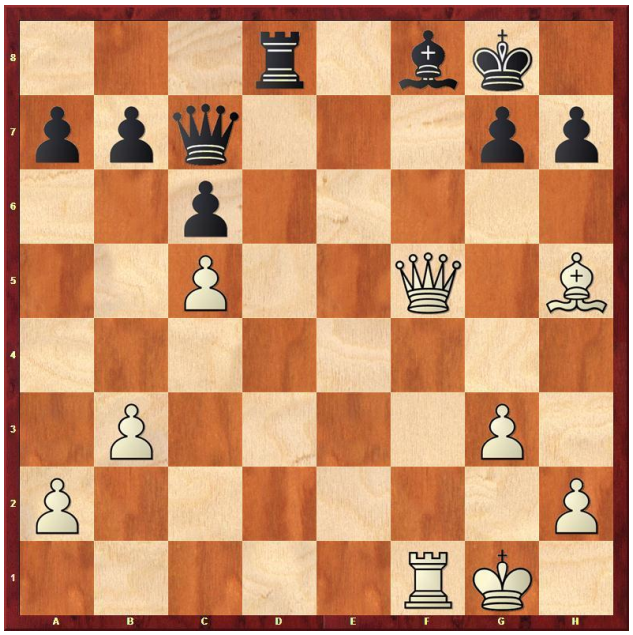

Trait aux blancs !

4.

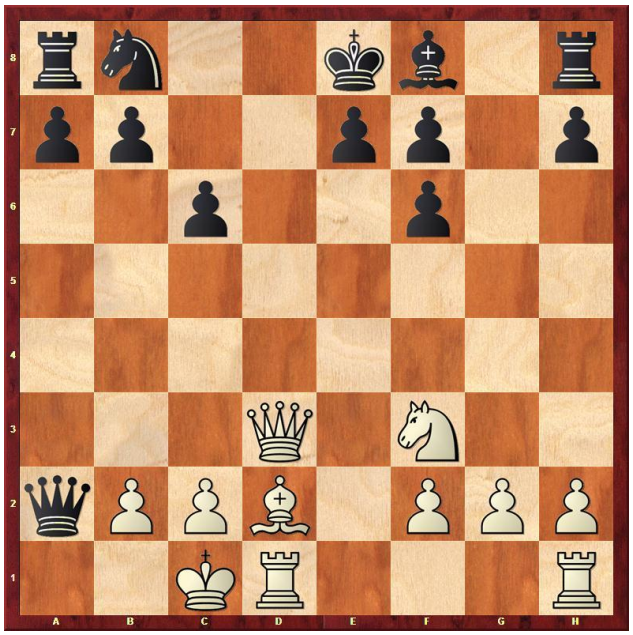

Trait aux blancs !

5.

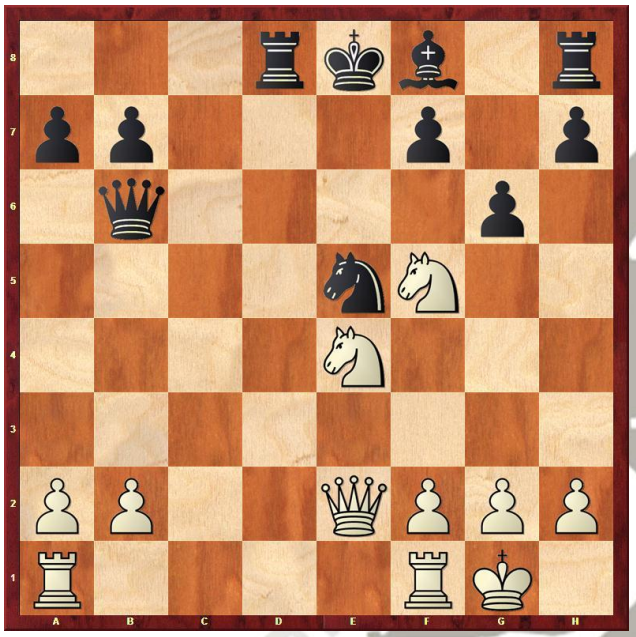

Trait aux blancs !

6.

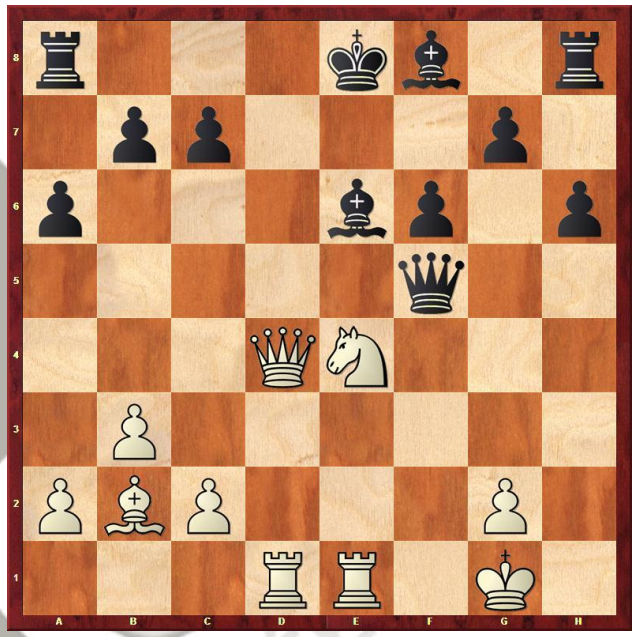

Trait aux blancs !

7.

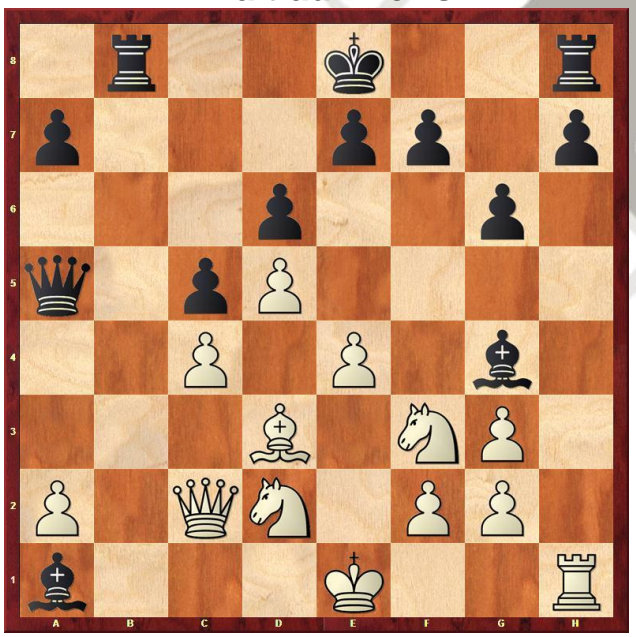

Trait aux noirs !

8.

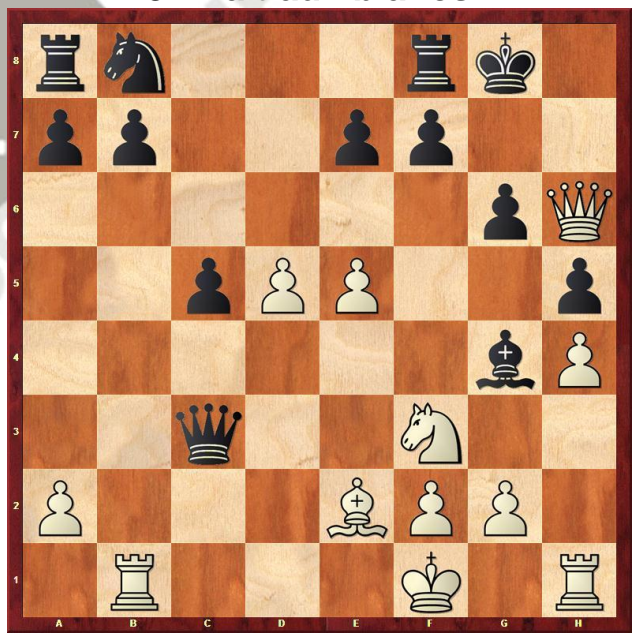

Trait aux blancs !

Copyright 2011 Simon LE MAREC – L'Echiquier Domloupéen

Copyright 2011 Simon LE MAREC – L'Echiquier Domloupéen

9.

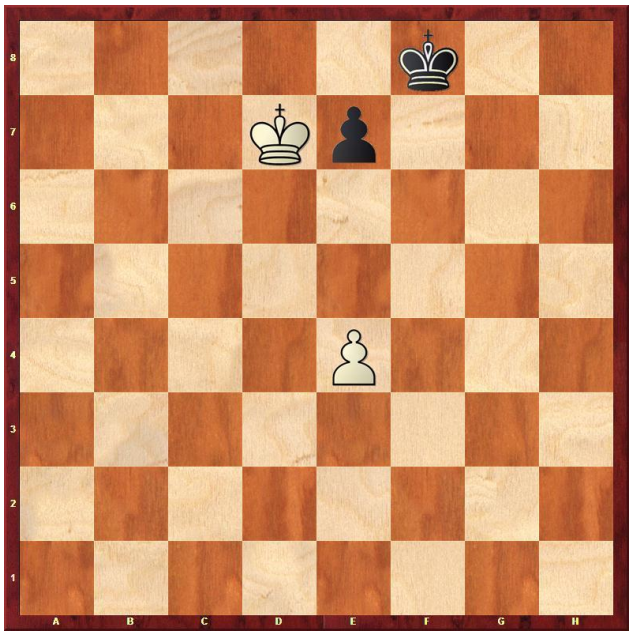

Trait aux noirs !

10.

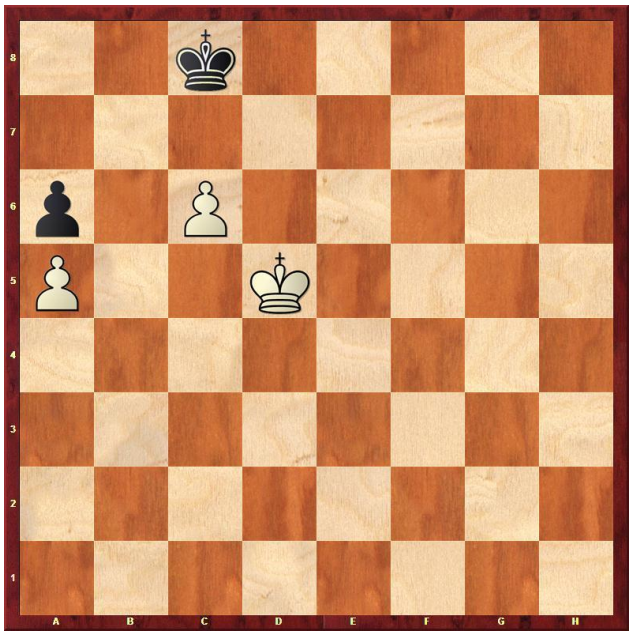

Trait aux blancs !

11. Trait aux blancs !

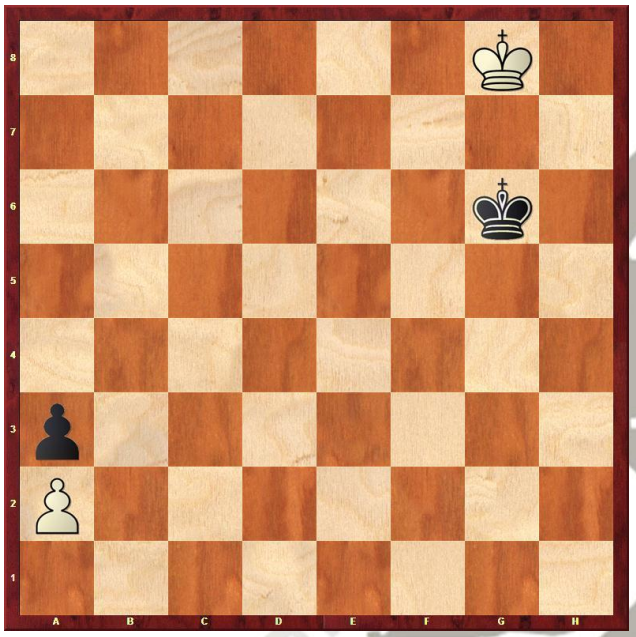

12 Trait aux blancs !

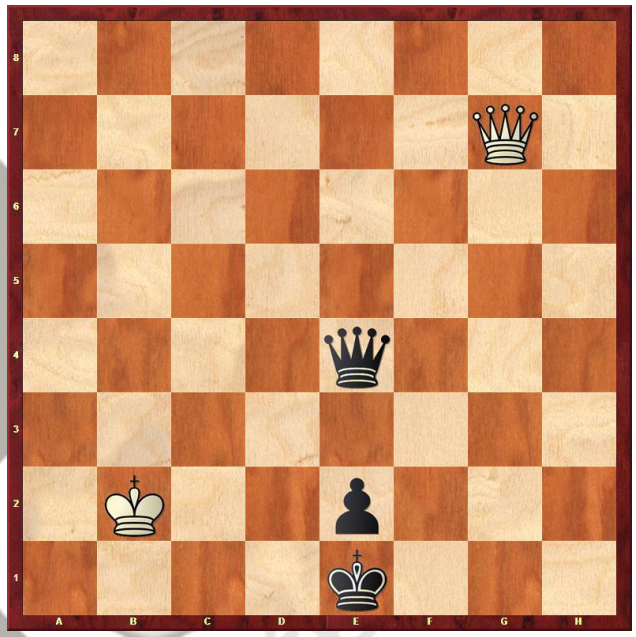

13.

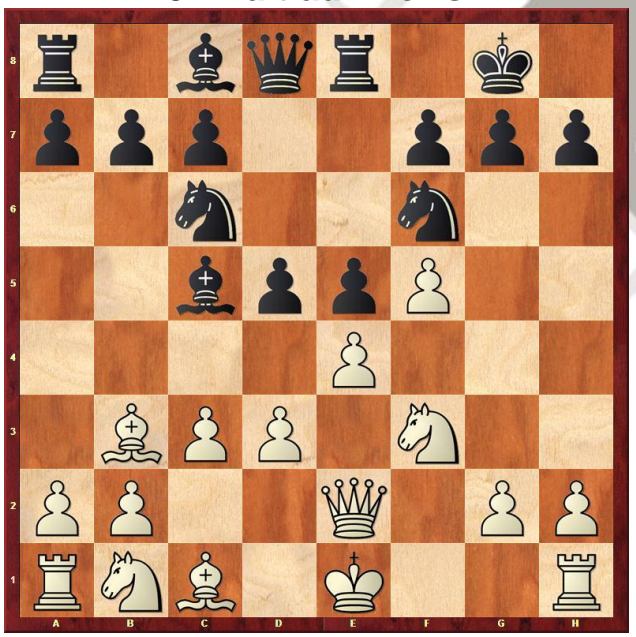

Trait aux noirs !

14.

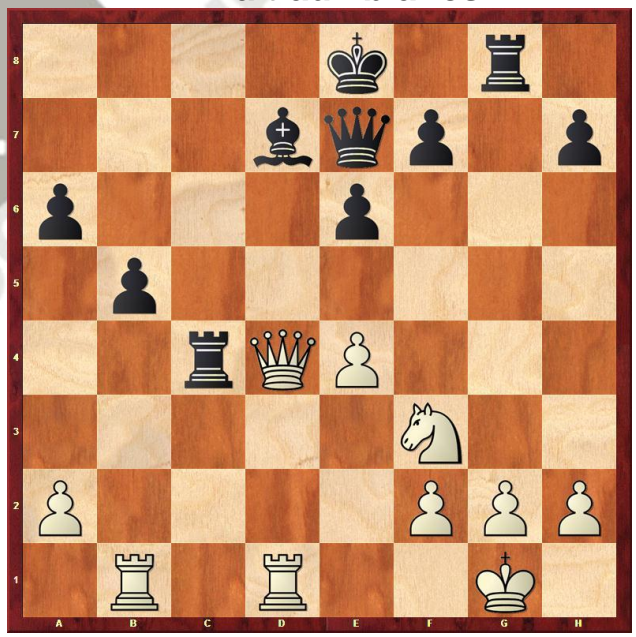

Trait aux blancs !

Copyright 2011 Simon LE MAREC – L'Echiquier Domloupéen

Copyright 2011 Simon LE MAREC – L'Echiquier Domloupéen

15.

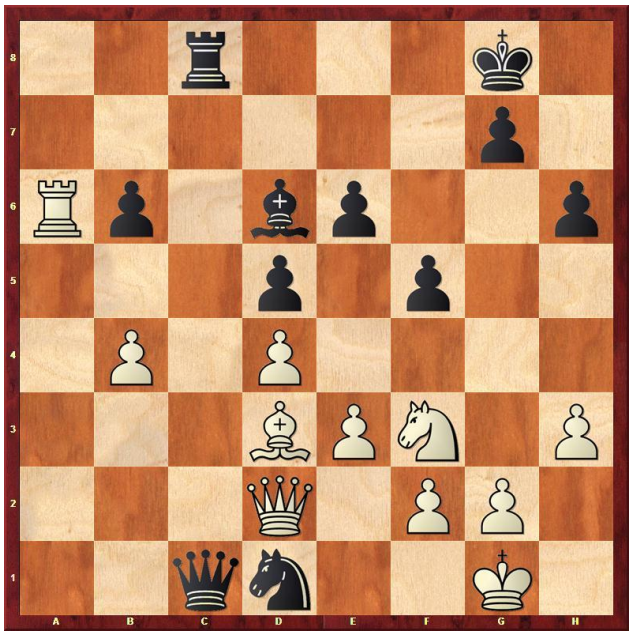

Trait aux blancs !

16.

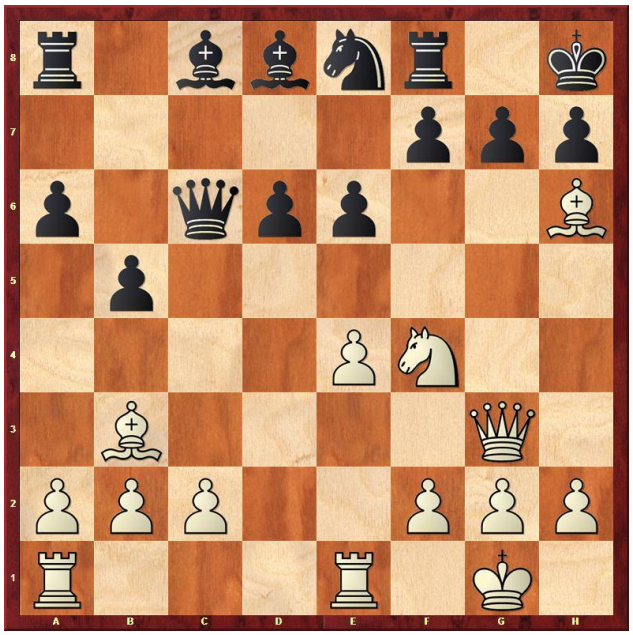

Trait aux blancs !

17.

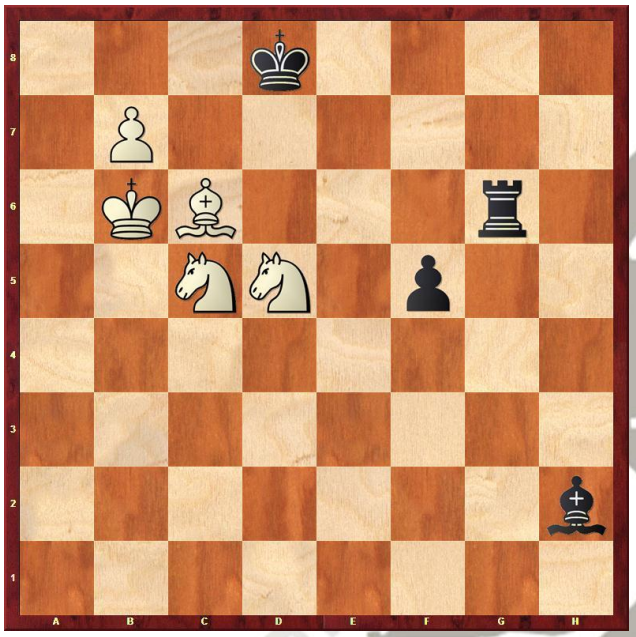

Trait aux blancs !

18.

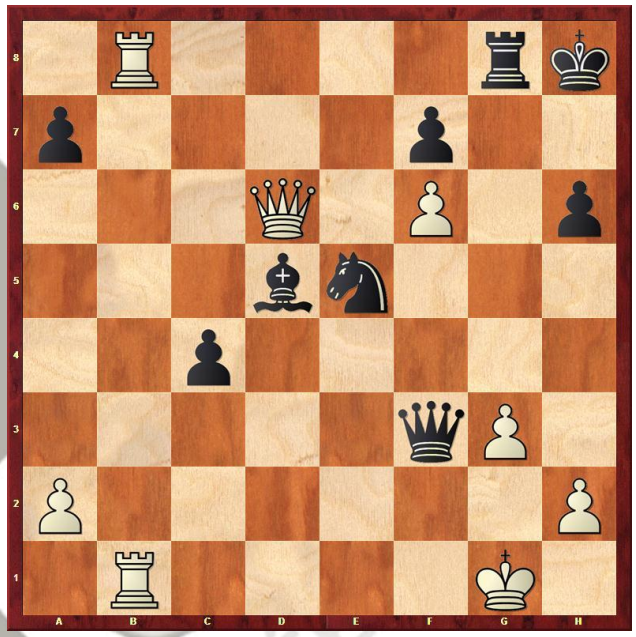

Trait aux blancs !

19.

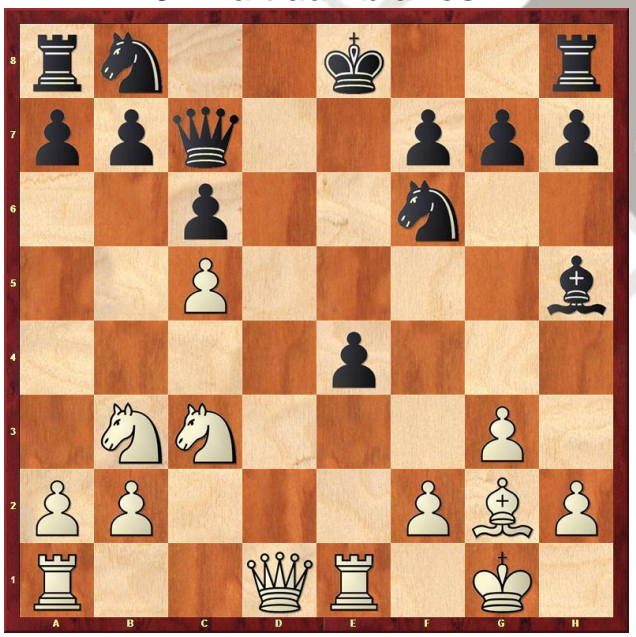

Trait aux blancs !

20.

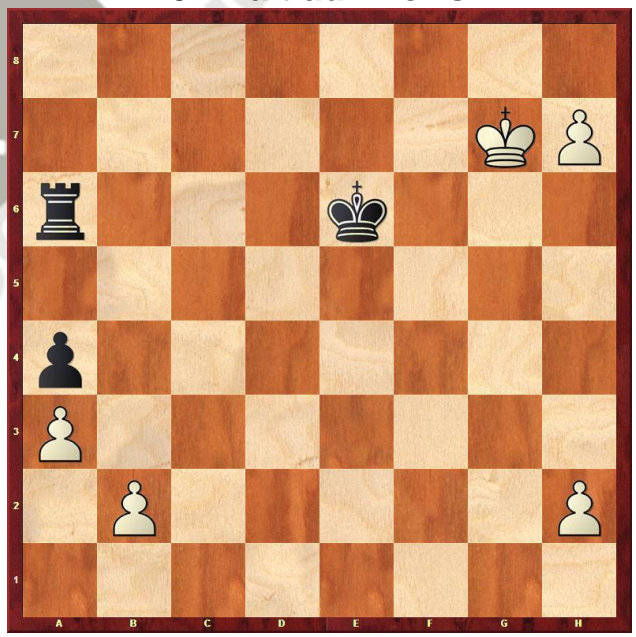

Trait aux noirs !

Copyright 2011 Simon LE MAREC – L'Echiquier Domloupéen

Copyright 2011 Simon LE MAREC – L'Echiquier Domloupéen

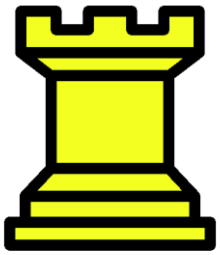

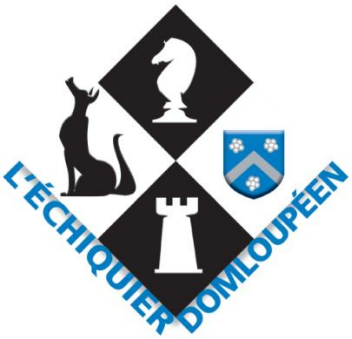

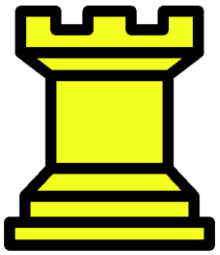

Parcours de la tour (1h)

Samedi 4 juin 2011

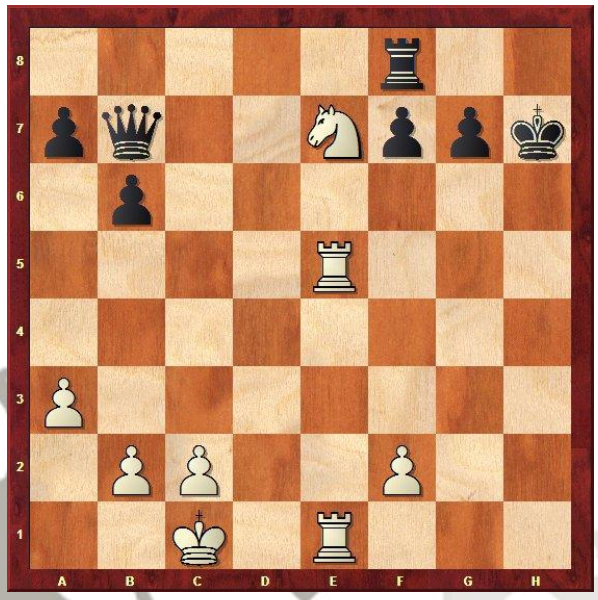

exemple :
Trait aux blancs !

(il faut donner le meilleur coup à jouer et les variantes)

1.

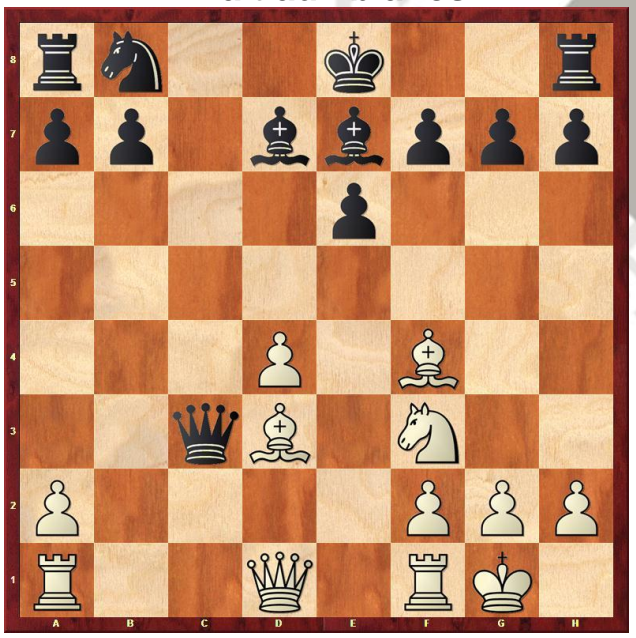

Trait aux blancs !

2.

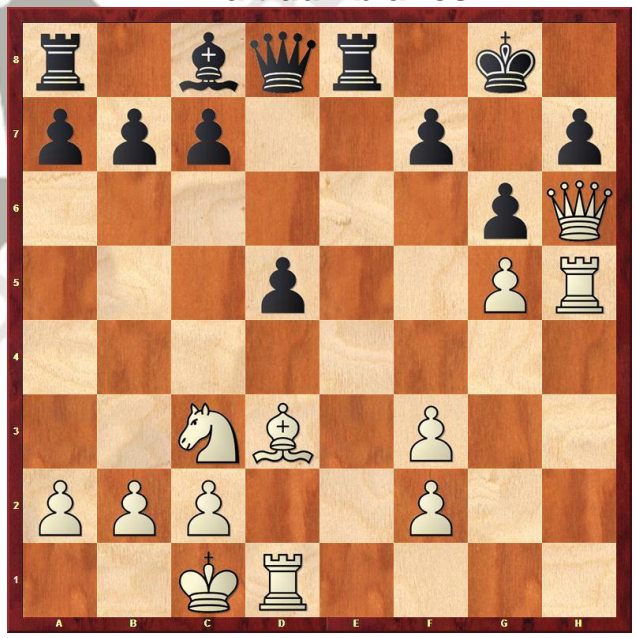

Trait aux blancs !

Copyright 2011 Simon LE MAREC – L'Echiquier Domloupéen

Copyright 2011 Simon LE MAREC – L'Echiquier Domloupéen

3.

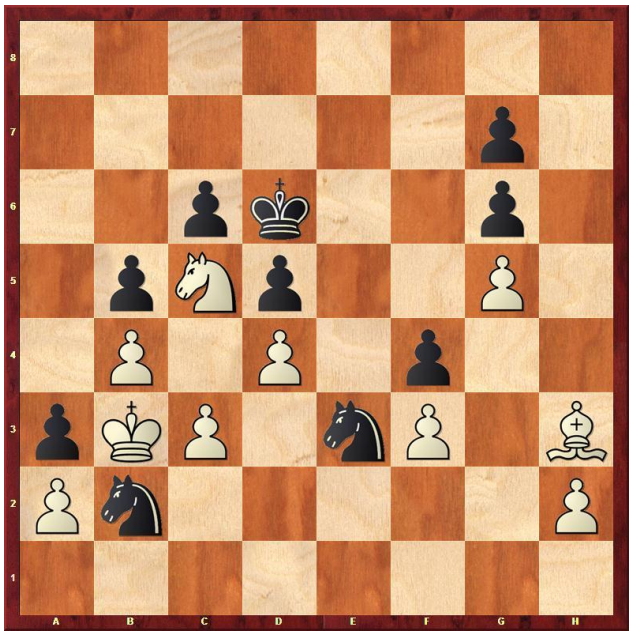

Trait aux noirs !

4.

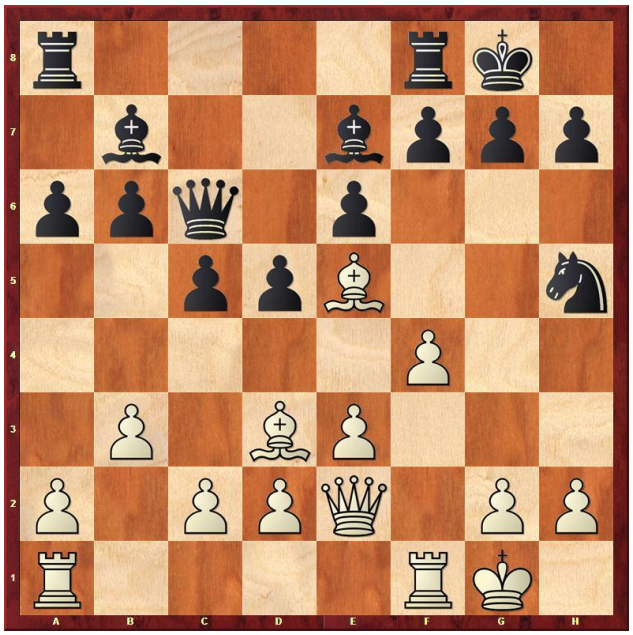

Trait aux blancs !

5.

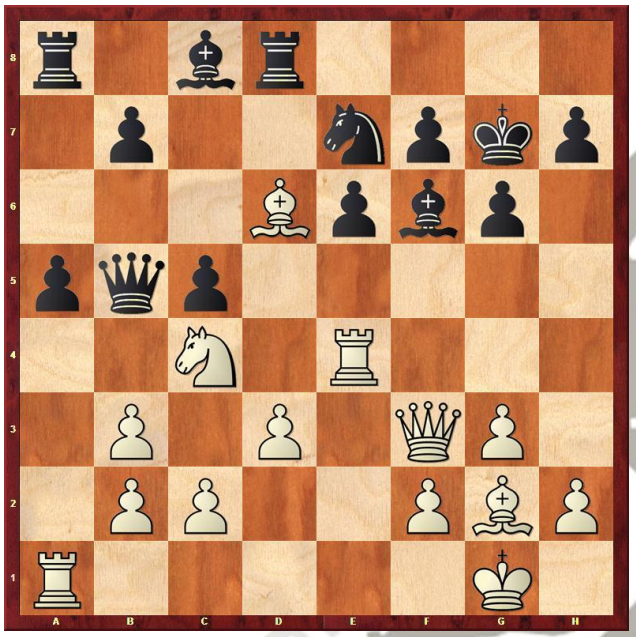

Trait aux blancs !

6.

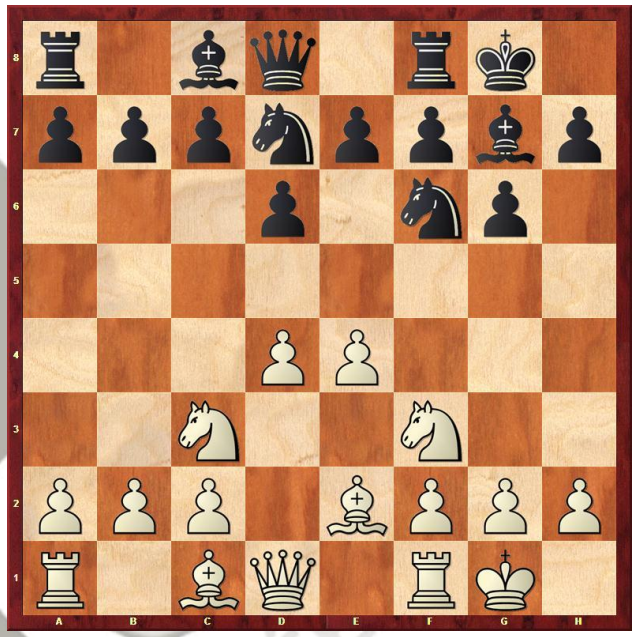

Trait aux blancs !

7.

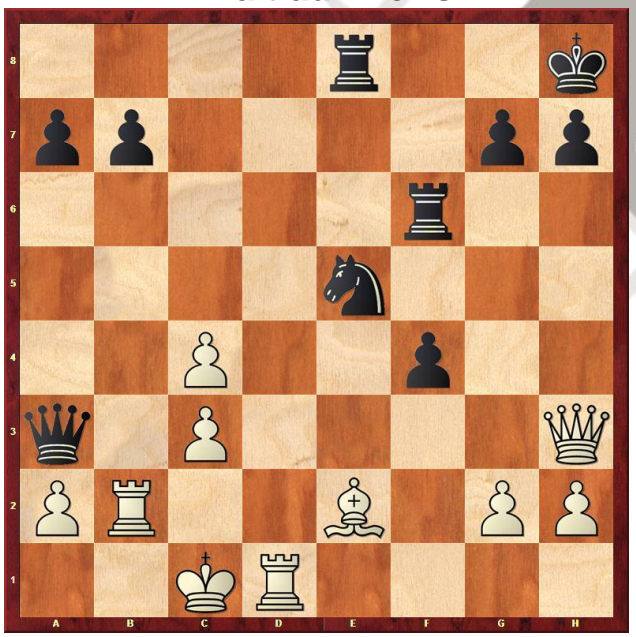

Trait aux noirs !

8.

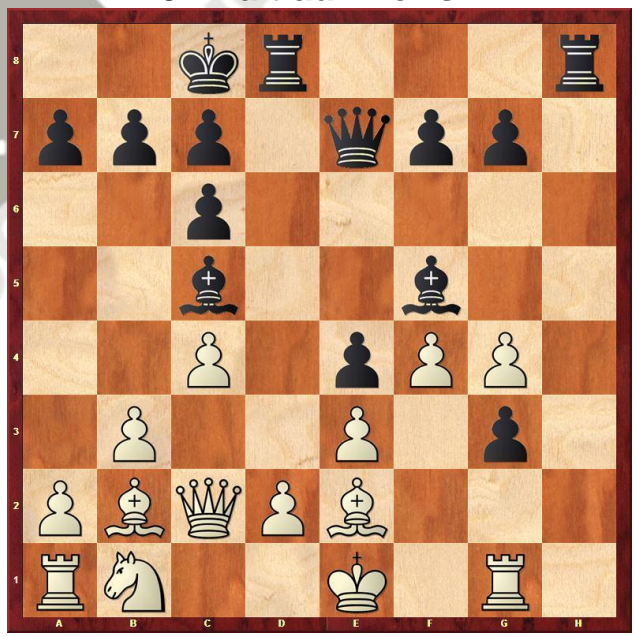

Trait aux noirs !

Copyright 2011 Simon LE MAREC – L'Echiquier Domloupéen

Copyright 2011 Simon LE MAREC – L'Echiquier Domloupéen

9.

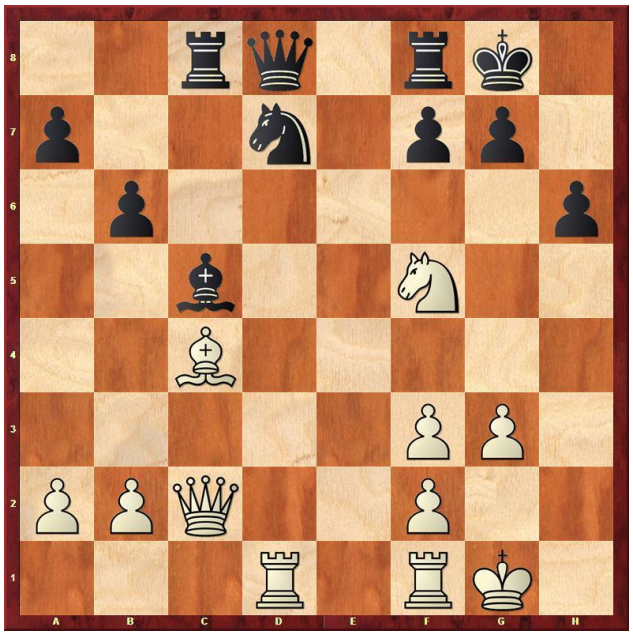

Trait aux blancs !

10.

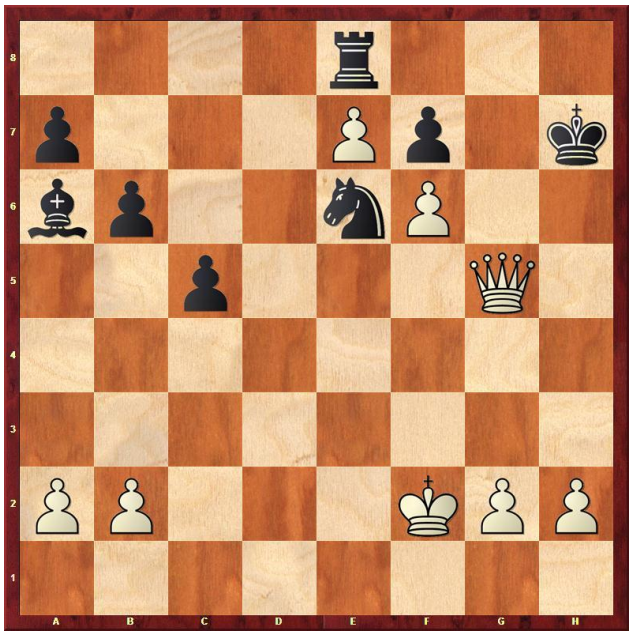

Trait aux blancs !

11.

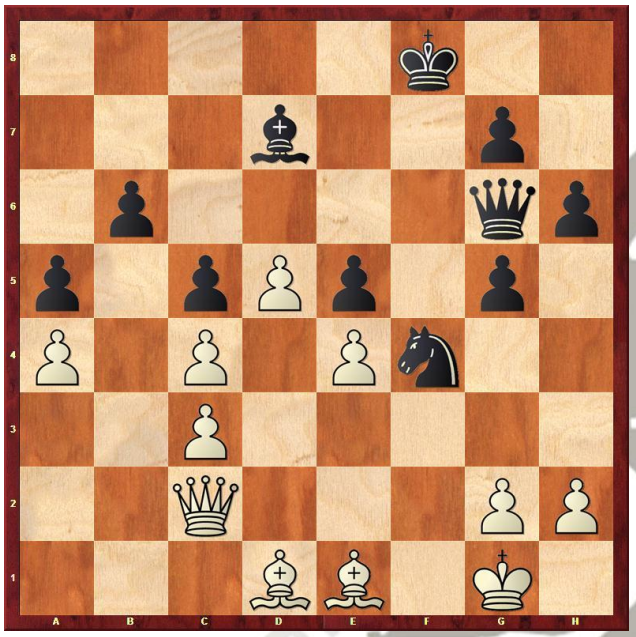

Trait aux noirs !

12.

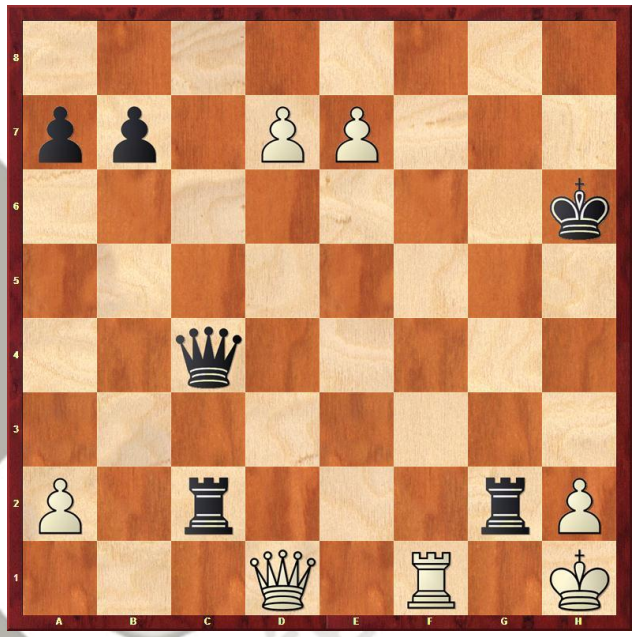

Trait aux blancs !

13.

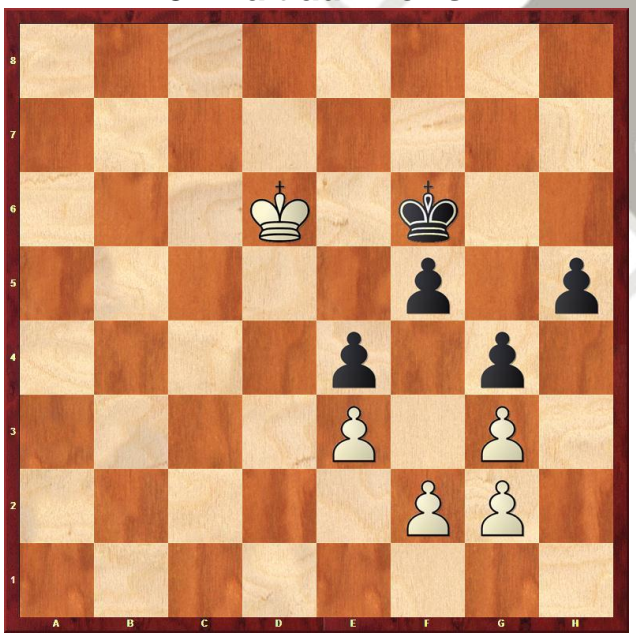

Trait aux noirs !

14.

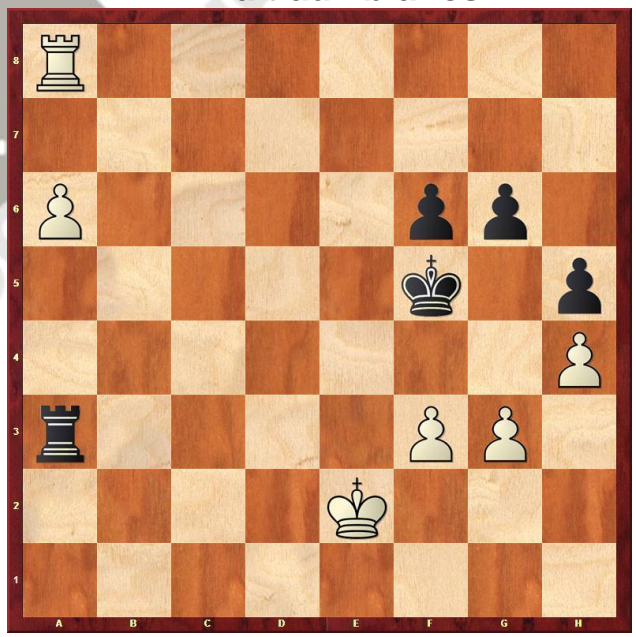

Trait aux blancs !

Copyright 2011 Simon LE MAREC – L'Echiquier Domloupéen

Copyright 2011 Simon LE MAREC – L'Echiquier Domloupéen

15.

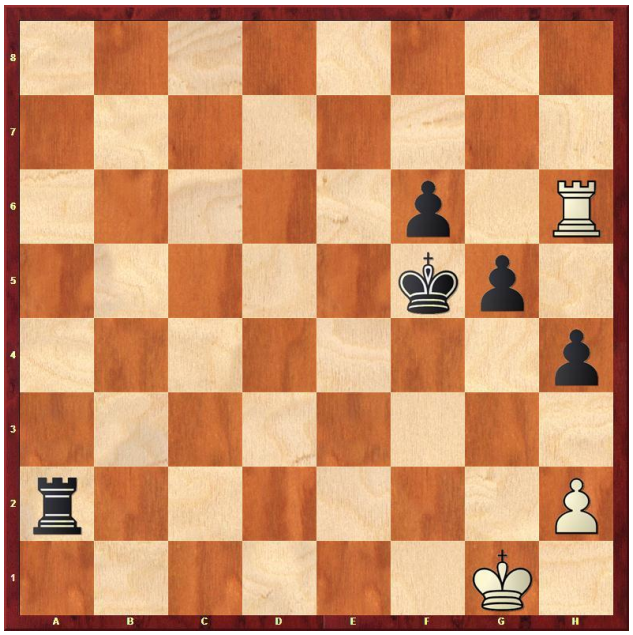

Trait aux noirs !

16.

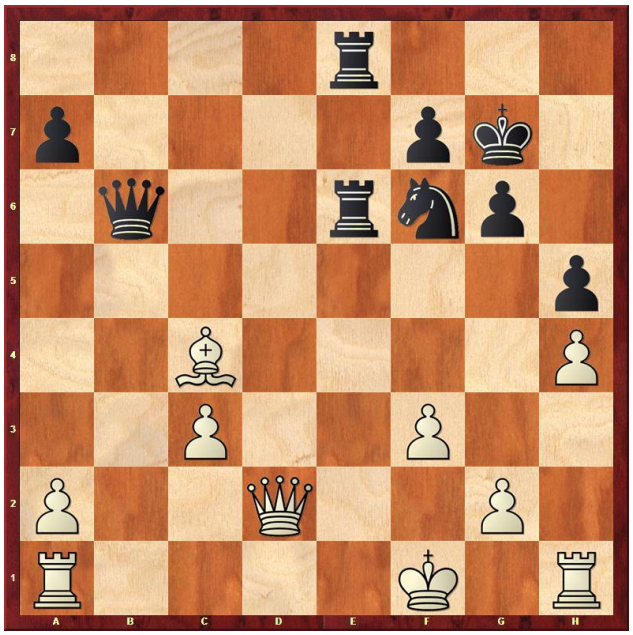

Trait aux noirs !

17.

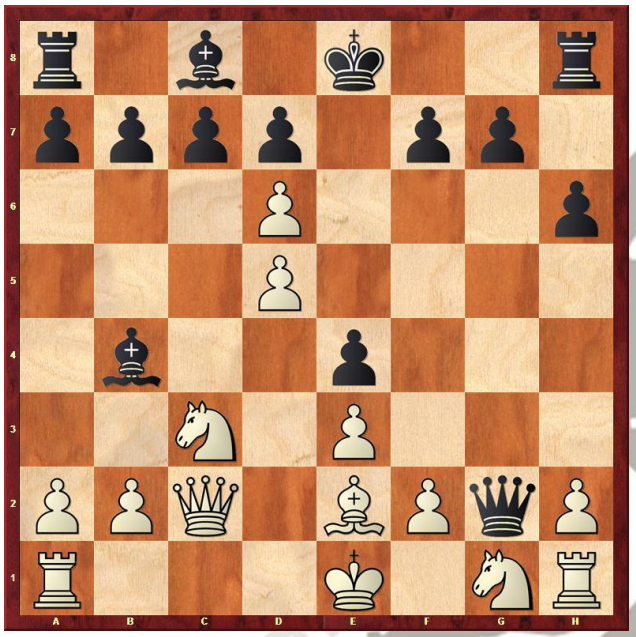

Trait aux blancs !

18.

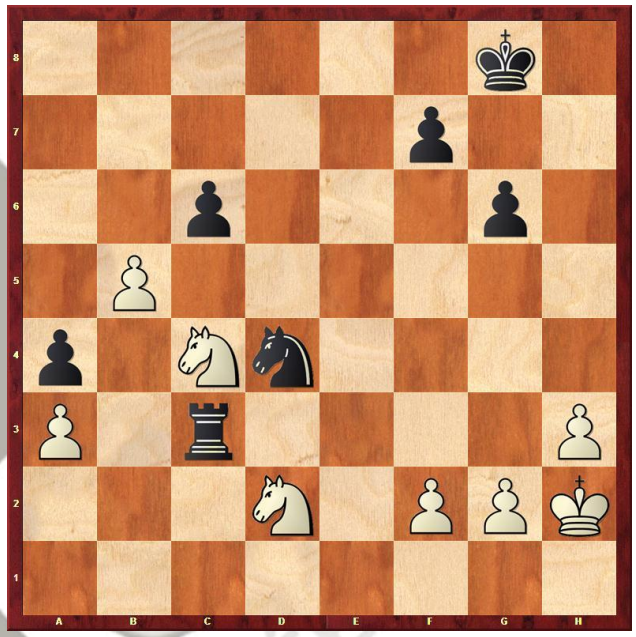

Trait aux blancs !

19.

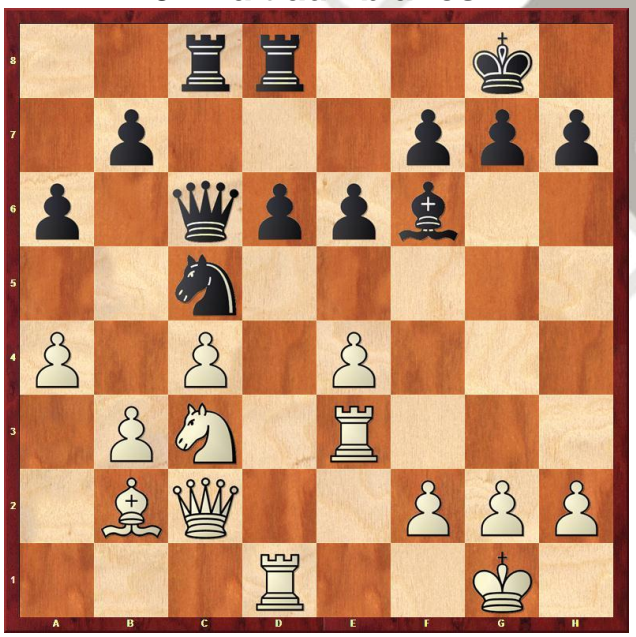

Trait aux blancs !

20.

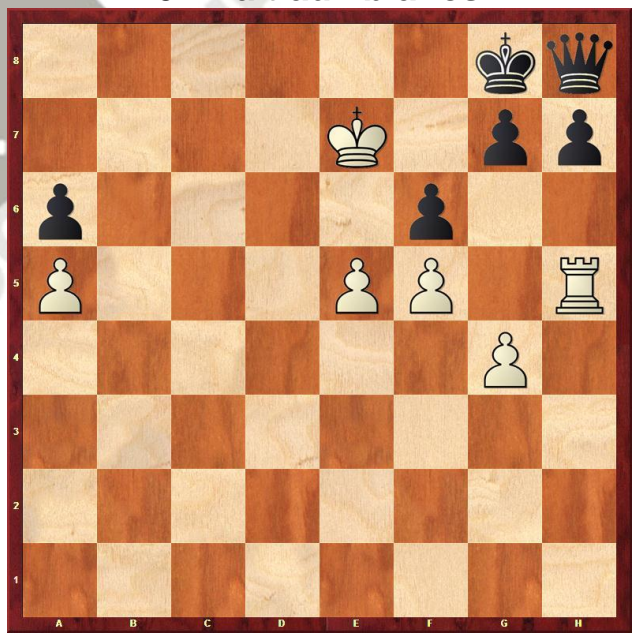

Trait aux blancs !

Copyright 2011 Simon LE MAREC – L'Echiquier Domloupéen

Copyright 2011 Simon LE MAREC – L'Echiquier Domloupéen

Parcours du pion

Nom : **Prénom :**

n°	*Réponse*	*Points*
1		
2		
3		
4		
5		
6		
7		
8		
9		
10		
11		
12		
13		
14		
15		
16		
17		
18		
19		
20		
Total		

Copyright 2011 Simon LE MAREC – L'Echiquier Domloupéen

Copyright 2011 Simon LE MAREC – L'Echiquier Domloupéen

Parcours du cavalier

Nom : **Prénom :**

n°	*Réponse*	*Points*
1		
2		
3		
4		
5		
6		
7		
8		
9		
10		
11		
12		
13		
14		
15		
16		
17		
18		
19		
20		
Total		

Copyright 2011 Simon LE MAREC – L'Echiquier Domloupéen

Copyright 2011 Simon LE MAREC – L'Echiquier Domloupéen

Parcours du fou

Nom : **Prénom :**

n°	*Réponse*	*Points*
1		
2		
3		
4		
5		
6		
7		
8		
9		
10		
11		
12		
13		
14		
15		
16		
17		
18		
19		
20		
Total		

Copyright 2011 Simon LE MAREC – L'Echiquier Domloupéen

Copyright 2011 Simon LE MAREC – L'Echiquier Domloupéen

Parcours de la tour

Nom : **Prénom :**

n°	*Réponse*	*Points*
1		
2		
3		
4		
5		
6		
7		
8		
9		
10		
11		
12		
13		
14		
15		
16		
17		
18		
19		
20		
Total		

Copyright 2011 Simon LE MAREC – L'Echiquier Domloupéen